Animal Addition

Add together the animals that are in each box and write your answer in the box to the right.

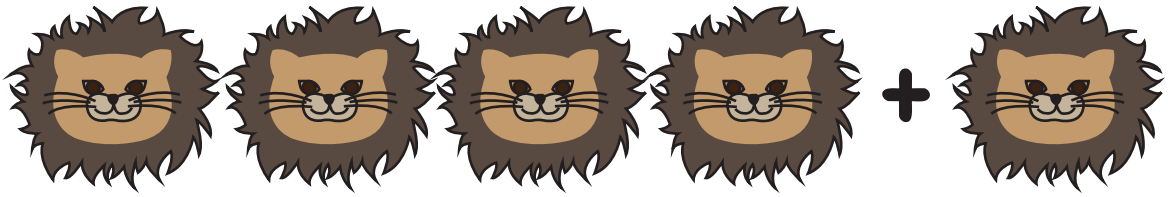	4+1= _____
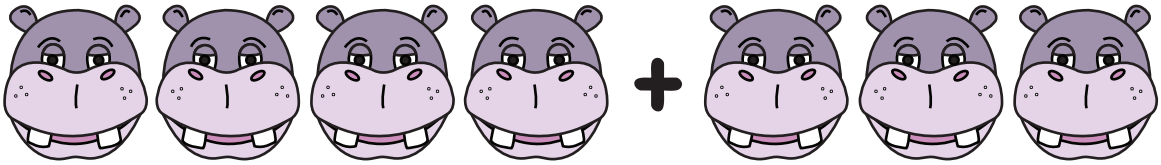	4+3= _____
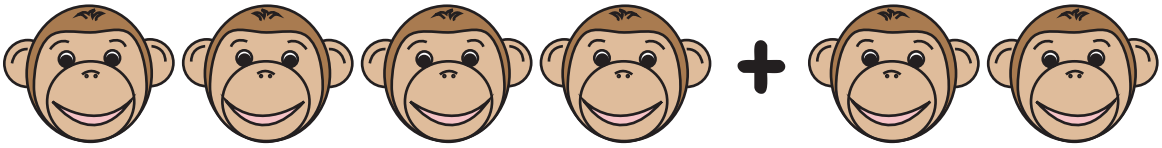	4+2= _____
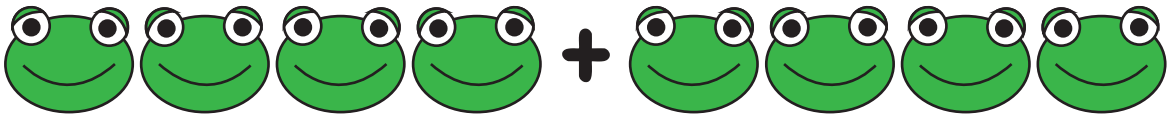	4+4= _____

© ThuVienTiengAnh.Com