Name Date

EXPLORING FRACTIONS

Look at the square below.

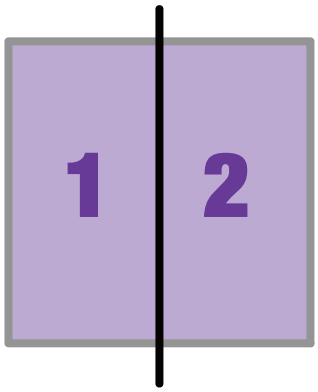

The square has 2 equal parts. They are both exactly the same shape and size.

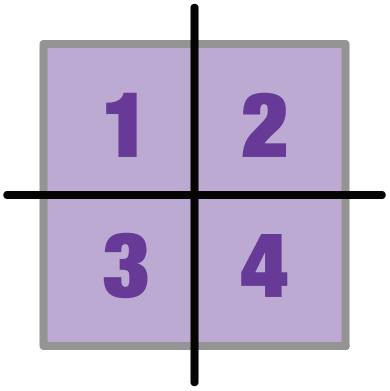

The square has 4 equal parts. They are both exactly the same shape and size.

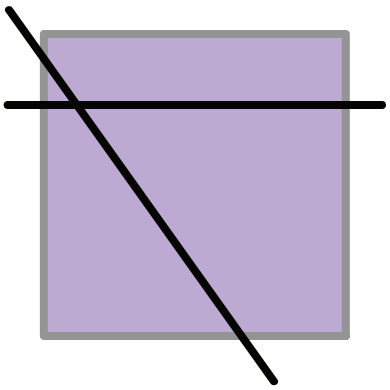

The square has no equal parts. They are not the same size or shape.

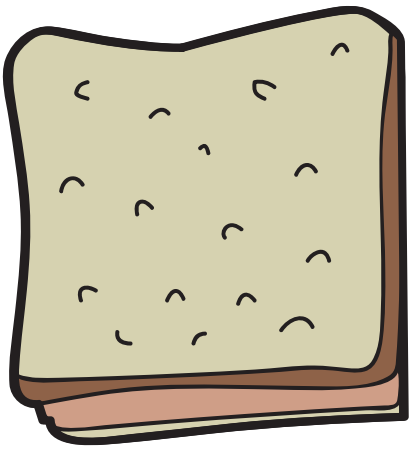

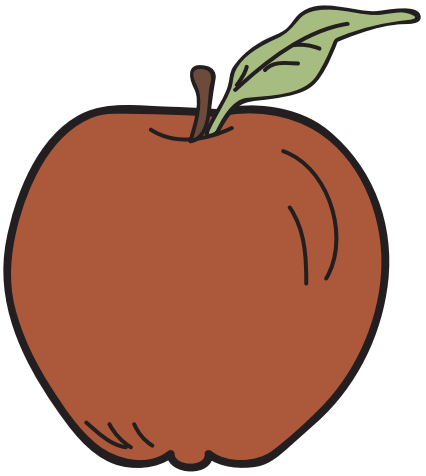

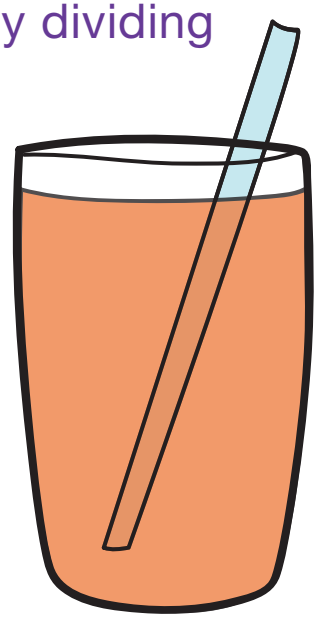

Help John share his lunch with his friends by dividing each food into equal parts!

Divide the sandwich into four equal parts.

Divide the apple into two equal parts.

Divide the juice into three equal parts.

© ThuVienTiengAnh.Com