WHERE'S THE FACT FAMILY?

Find the numbers that work together to make a fact family. Draw a red box around the number set to show that they go together.

5	8	13	2	10	4	3	11	4	2	14	8	3	11
1	4	5	11	1	19	10	10	2	1	12	1	13	6
6	13	3	6	8	2	12	8	6	9	8	7	1	8
9	10	9	2	2	1	9	5	4	9	2	12	5	2
7	4	2	3	10	7	5	4	3	5	8	11	3	1
8	2	3	9	3	8	3	11	2	7	2	8	7	15
7	9	1	8	1	2	9	4	9	10	9	18	10	5
2	1	8	5	8	9	4	7	11	5	11	8	5	6

RECORD YOUR EQUATIONS

Now, use the number sets above to write each complete fact family in the boxes below. Remember, you need two addition number sentences and two subtraction number sentences to make the fact family complete!

© ThuVienTiengAnh.Com

© ThuVienTiengAnh.Com