What Time Is It?

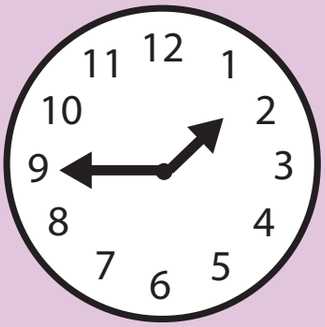

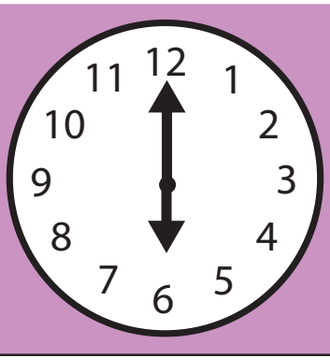

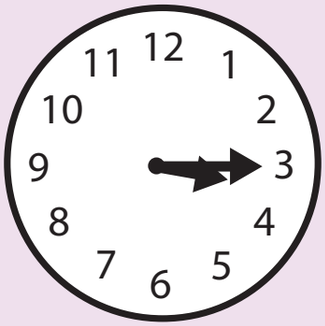

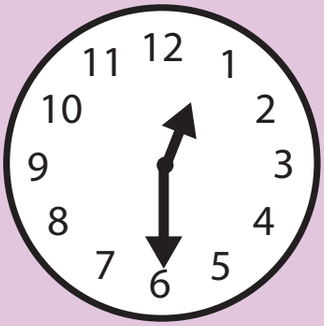

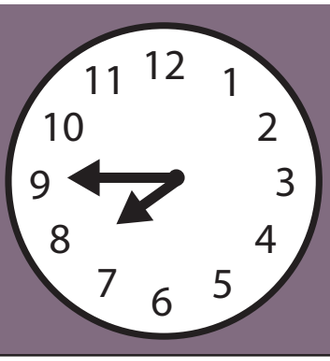

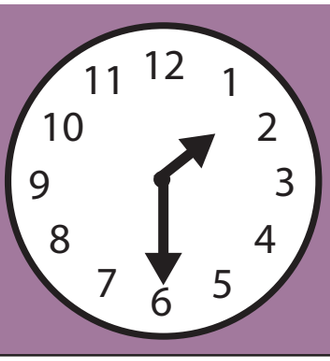

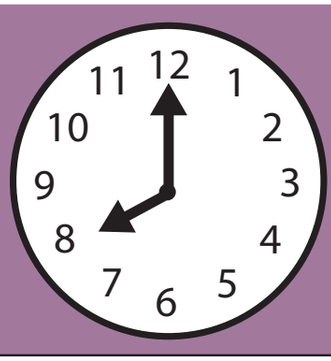

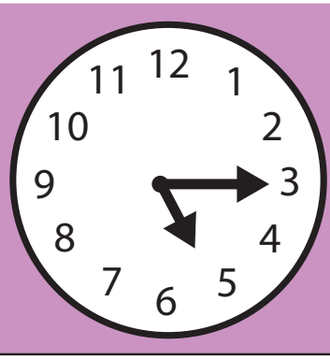

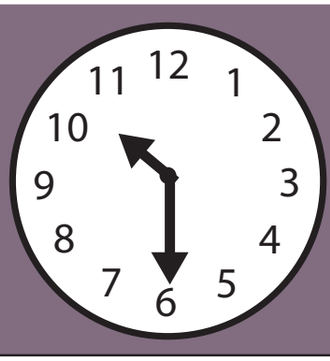

Write the time that each clock shows.

© ThuVienTiengAnh.Com

What Time is It?

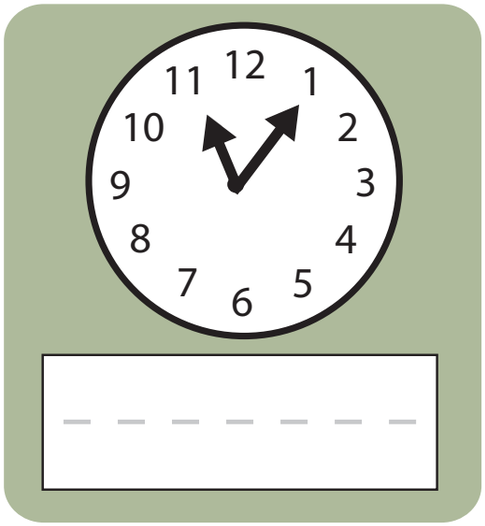

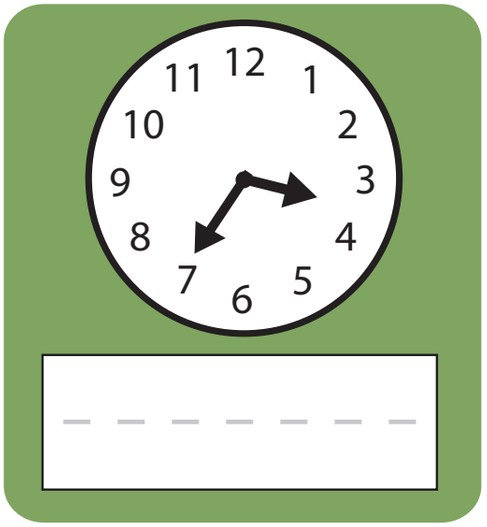

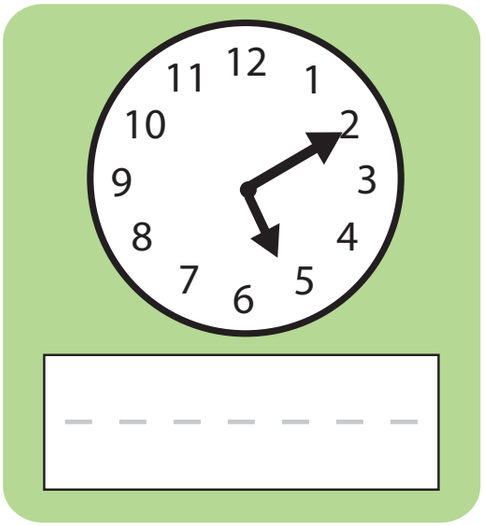

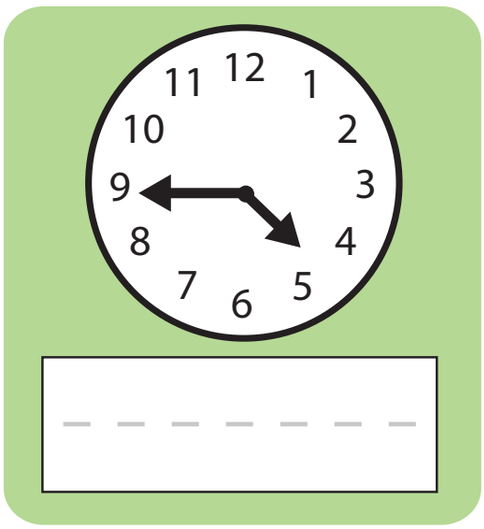

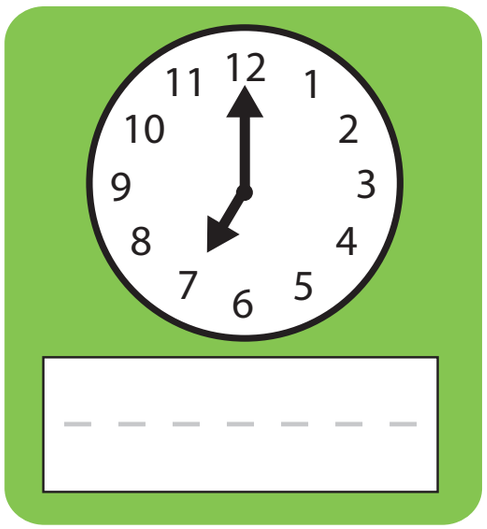

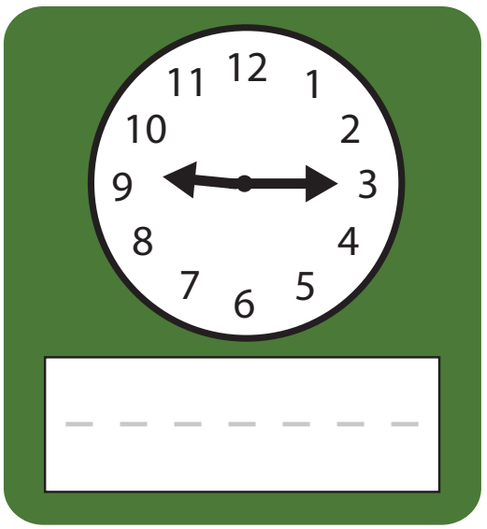

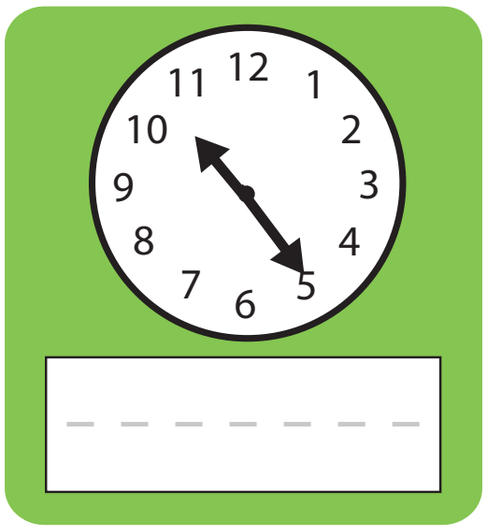

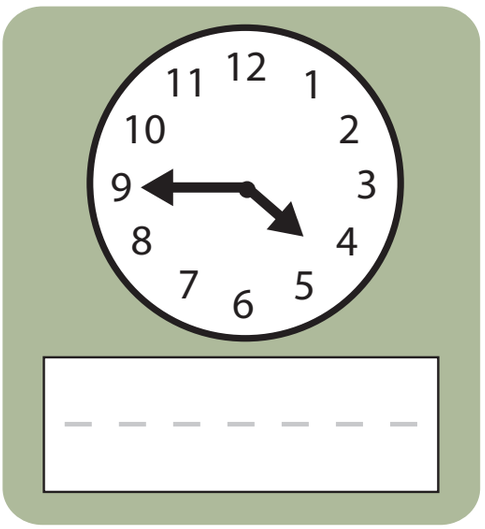

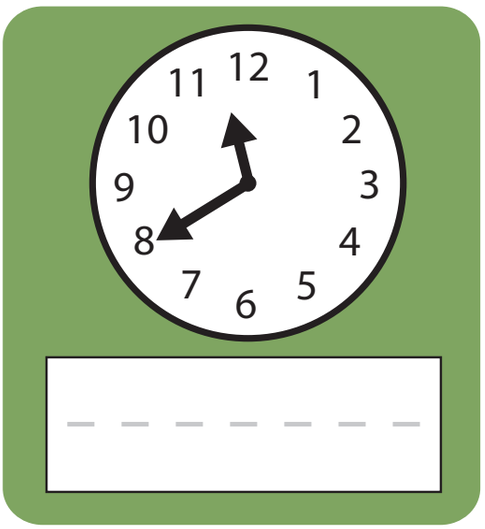

Write the digital time that each clock shows.

© ThuVienTiengAnh.Com