Name: _____ Date: _____

# WHAT'S MISSING?

**Directions:** Look at the numbers. These numbers represent the whole amount. Part of the whole is shown with the dots. Can you figure out how many dots are missing? Draw them in the blank box. Next, use the word bank to finish the sentence frame.

**8**

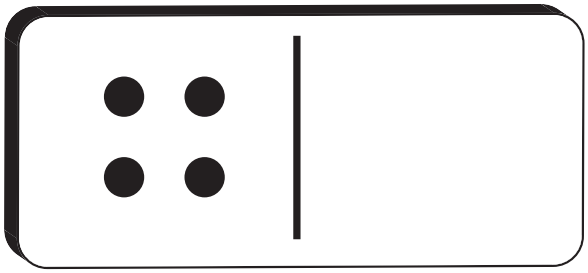

_____ **and** _____ **is** _____

**12**

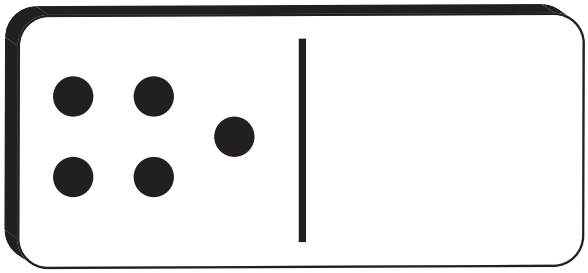

_____ **and** _____ **is** _____

**10**

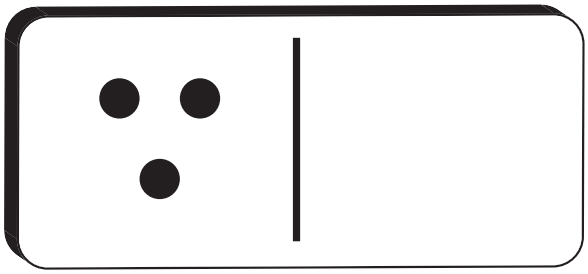

_____ **and** _____ **is** _____

**15**

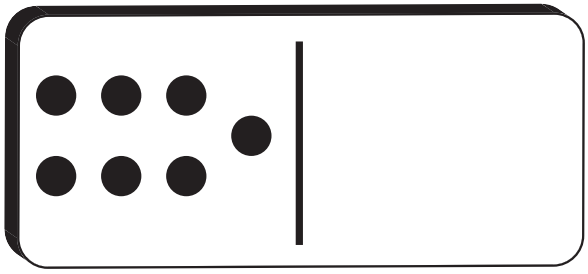

_____ **and** _____ **is** _____

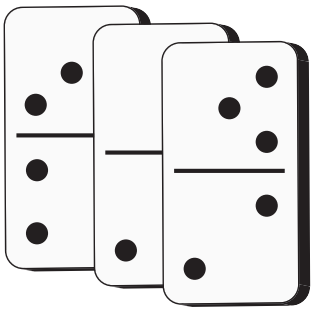

**WORD BANK**

four five twelve ten

eight seven three fifteen

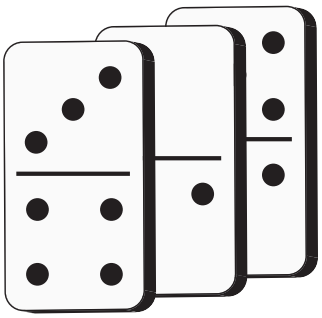

© ThuVienTiengAnh.Com