Triangles Sort

Triangles are shapes with 3 sides!

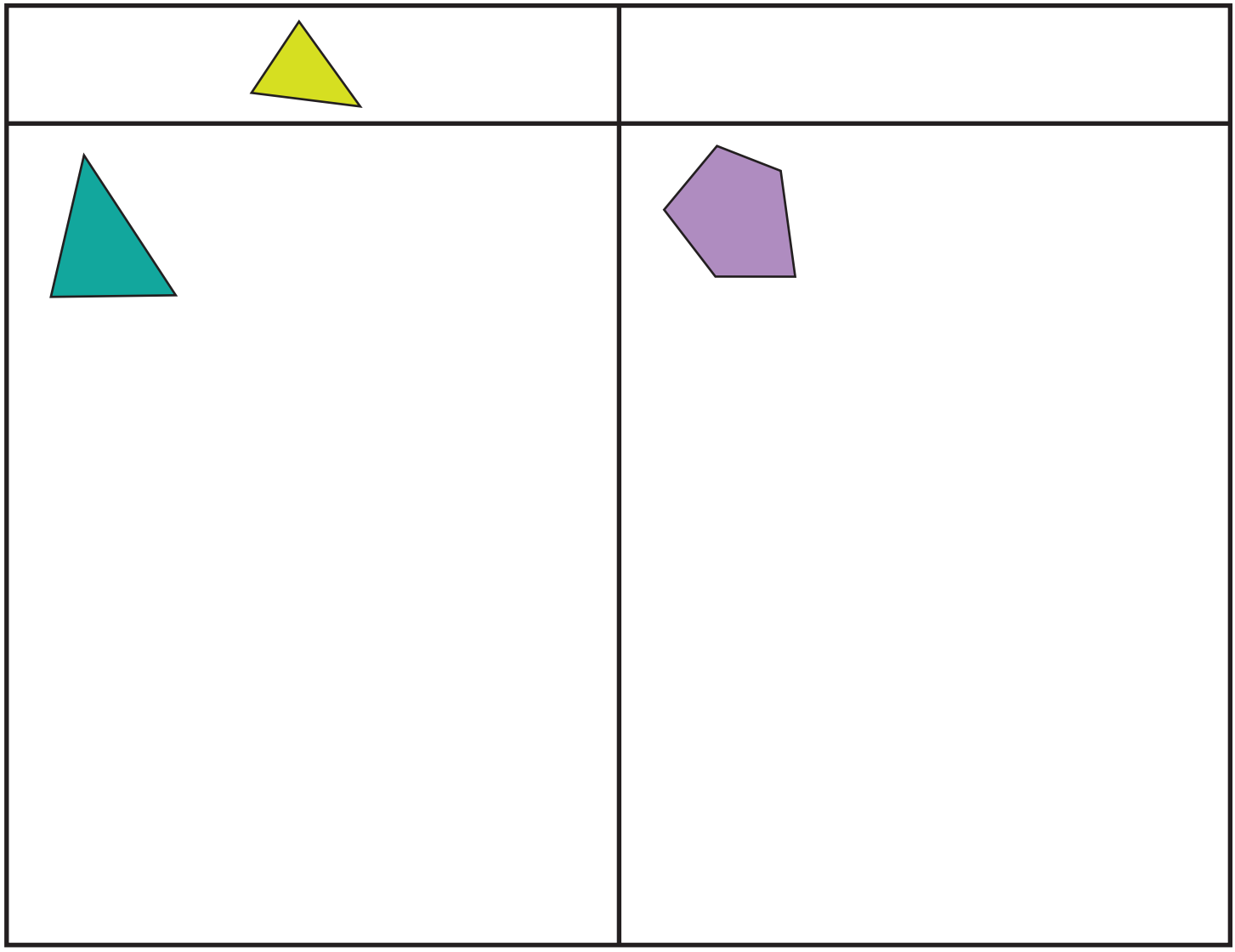

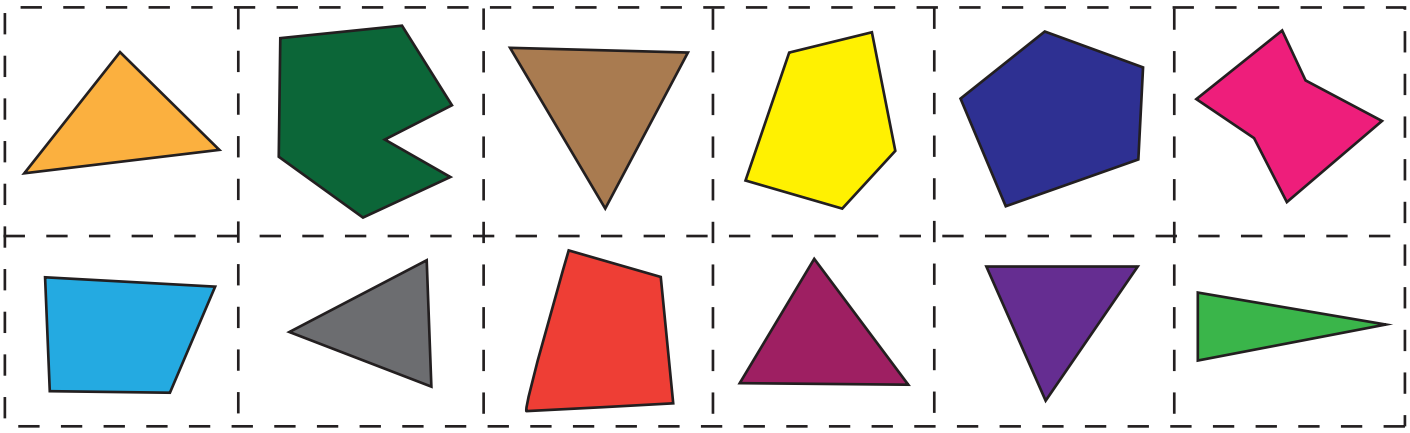

Can you find the shapes that have three sides and put them on the side of the chart where the triangles belong?

© ThuVienTiengAnh.Com