Name: _____ Date: _____

Trapezoids and Parallel Lines

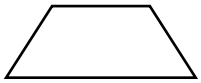

A **trapezoid** is a quadrilateral that has:

- Four sides
- Four corners
- At least one set of parallel lines

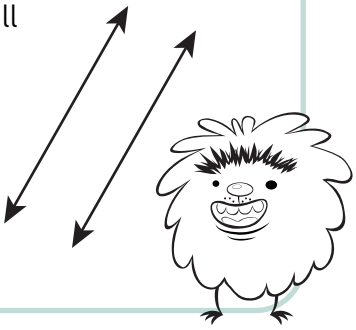

Parallel lines are lines that will never cross, or intersect.

*They are always the same distance apart, and they will never meet!

Part 1 - Identify Parallel Lines

Directions: *Highlight the set of parallel lines in each trapezoid.*

Tip: If you extend the lines in a trapezoid or other 2-D shape, you can see if the lines will intersect.

- If they do intersect, they are **not parallel** lines.
- If they do not intersect, they **are parallel** lines.

1.

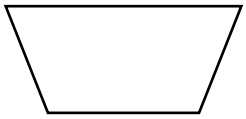

2.

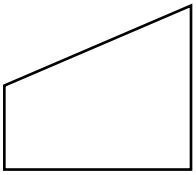

3.

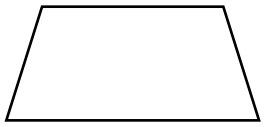

4.

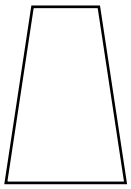

5.

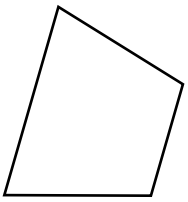

6.

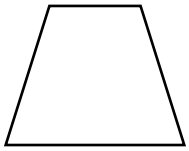

Part 2 - Compare 2-D Shapes

Directions: *In each problem below, color the shapes with parallel lines.*

7.

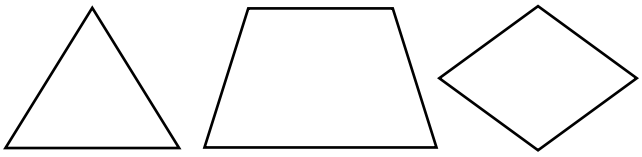

8.

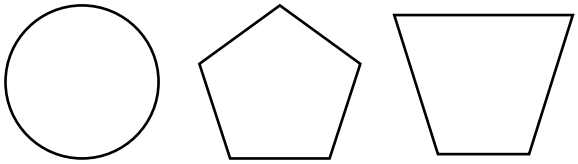

9.

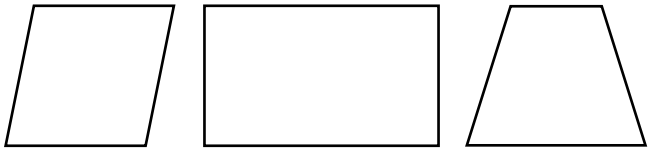

10.

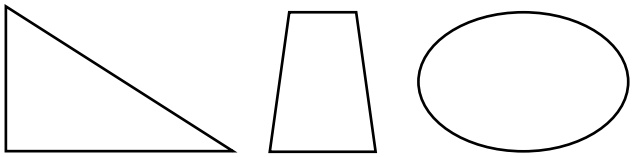

© ThuVienTiengAnh.Com