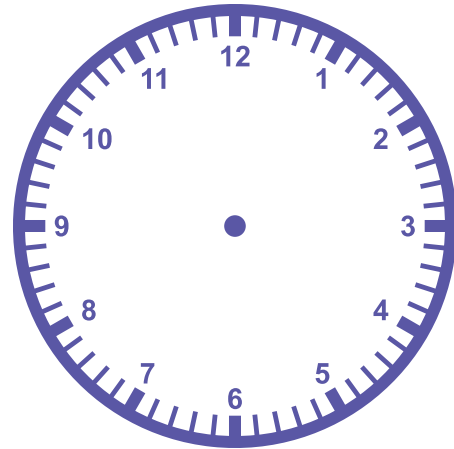




Time on Your Side #2

Circle the clock below that shows **7:20**.



The time is _____ .

Show **1:50** on the clock.

Alexis started riding her bike at 2:20 p.m. She arrived at the park at 3:40. How much time did it take Alexis to reach the park?
