TIME 2 TELL TIME

Can you tell what time it is?

Write down the time you see on each clock.

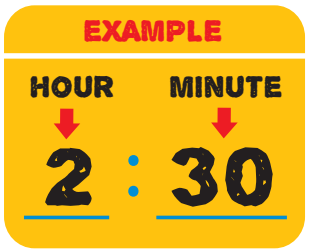

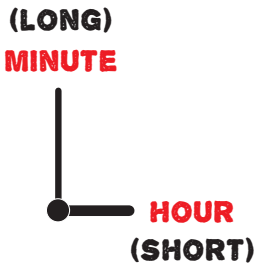

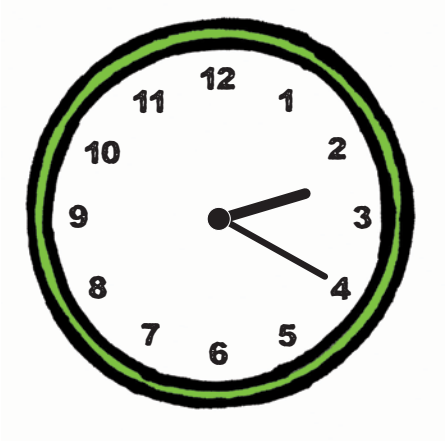

___ : ___

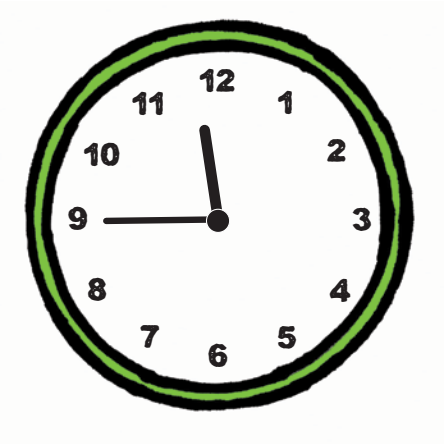

___ : ___

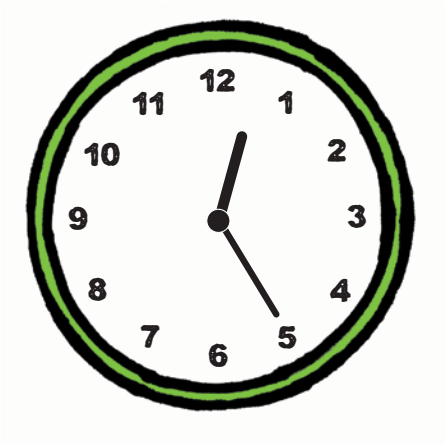

___ : ___

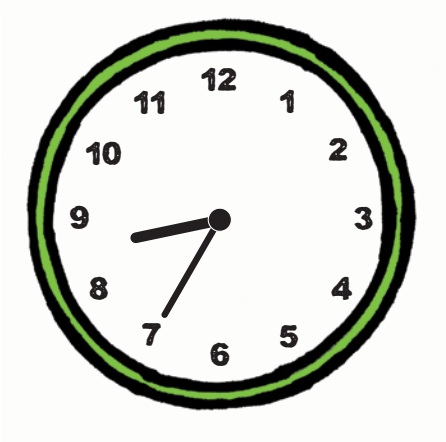

___ : ___

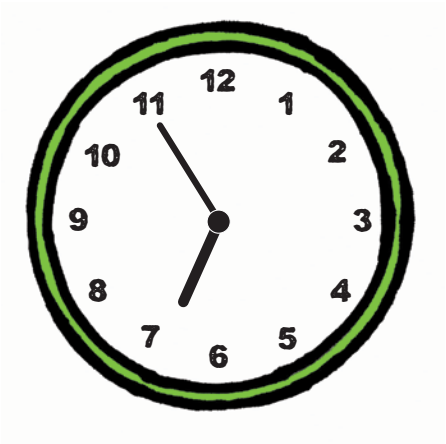

___ : ___

© ThuVienTiengAnh.Com