A Trip to the Zoo

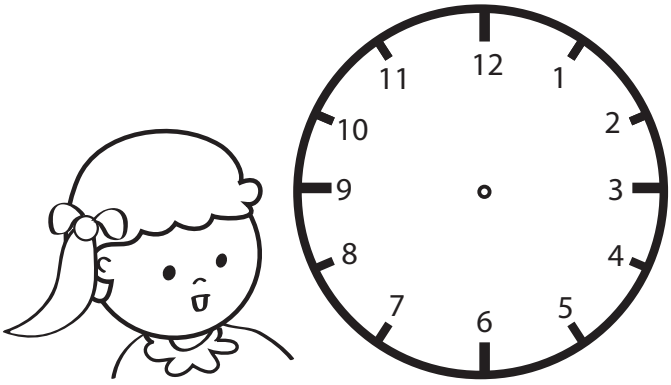

Draw the hands of each clock to show the correct time for each activity.

1. Arrive at the zoo at 11.35 am.

2.

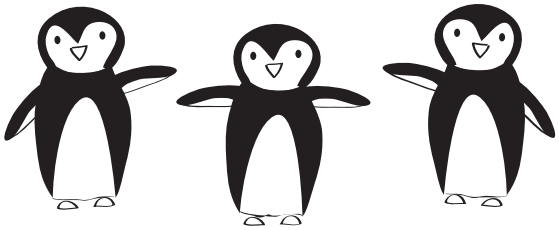

Watch the penguin show at 11:50 am.

3.

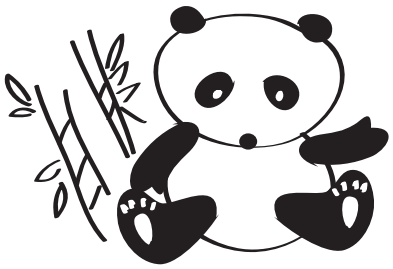

Visit the panda kingdom at 1.20 pm.

4.

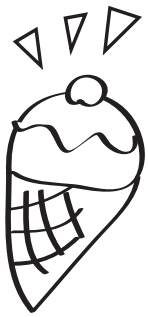

Have an ice cream at 3.45 pm.

5.

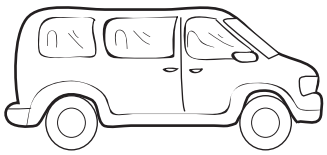

Leave the zoo at 4.10 pm.

Challenge!

How much time did you spend in total at the zoo? _____

© ThuVienTiengAnh.Com