Time: Quarter Hour (V)

Name_____ Date_____

Draw hands on each clock to show the time.

1.

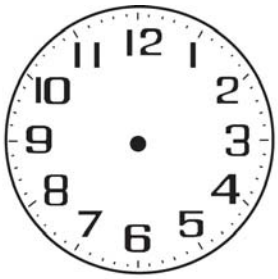

6:45

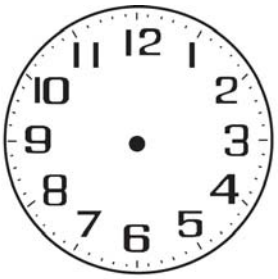

3:15

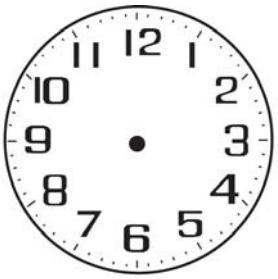

12:45

2.

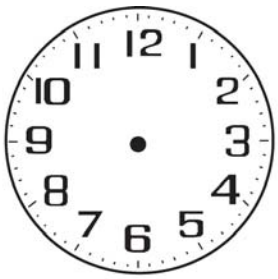

7:15

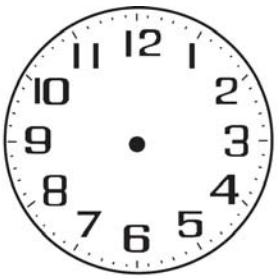

9:45

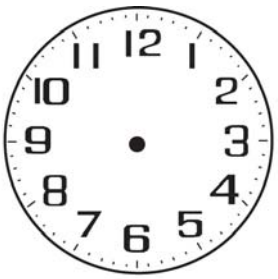

2:15

3.

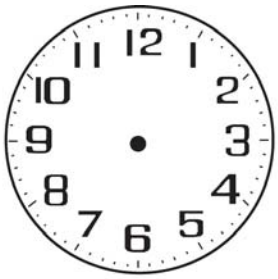

8:45

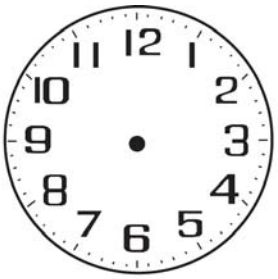

4:15

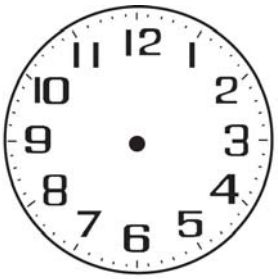

1:45

4.

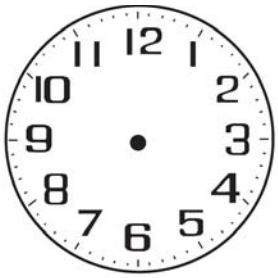

5:15

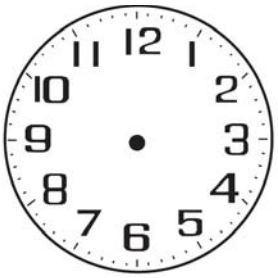

10:45

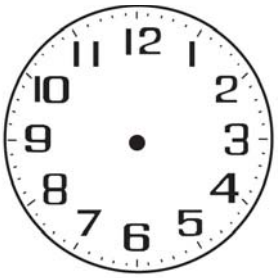

11:15

© ThuVienTiengAnh.Com