Name:_____ Date:_____

Review: Telling Time in 1-minute Intervals

Draw a line to match each clock to the correct written time.

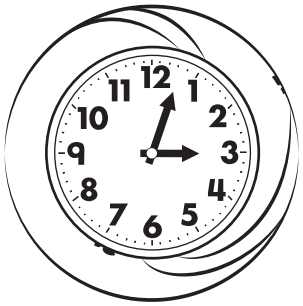

Forty-six minutes after ten

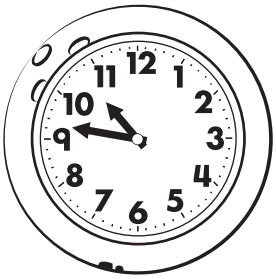

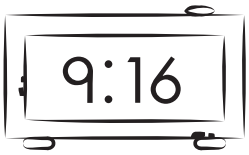

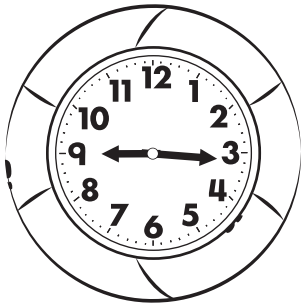

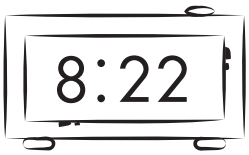

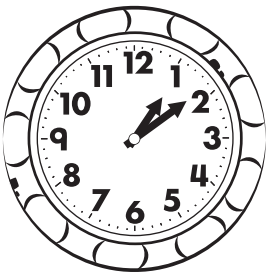

Thirty-seven minutes after six

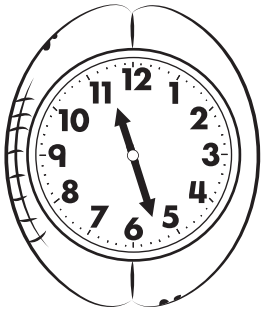

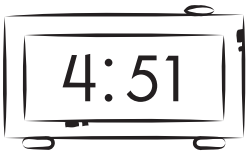

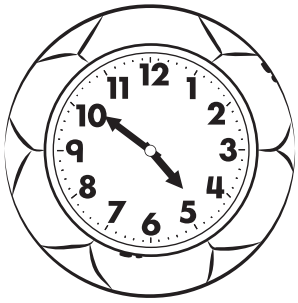

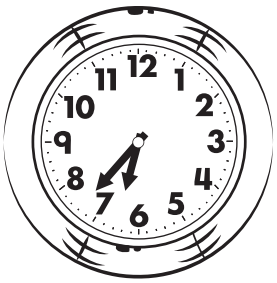

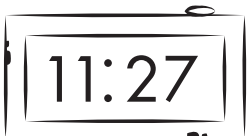

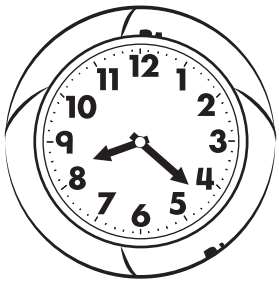

Nine minutes past one

Three minutes past three

© ThuVienTiengAnh.Com