Name: _____ Date: _____

Telling Time Check-in

Look at each clock carefully and write the time below.

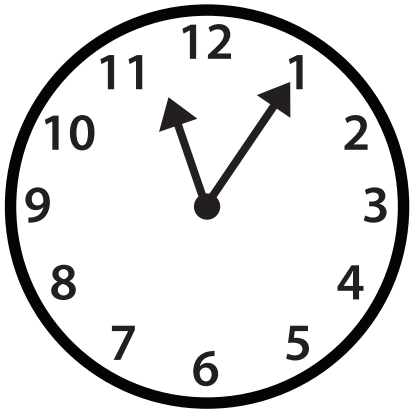

_____ : _____

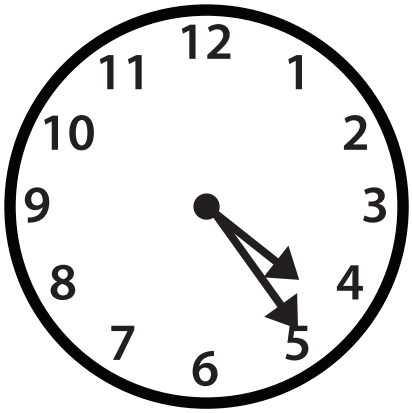

_____ : _____

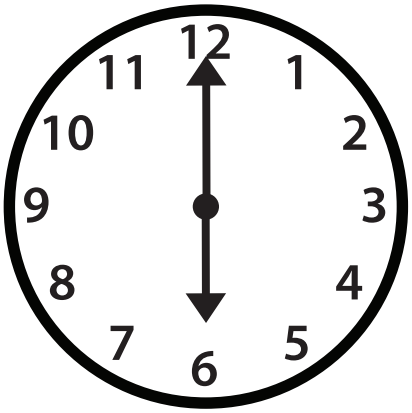

_____ : _____

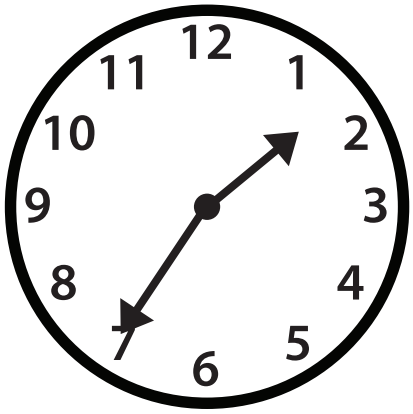

_____ : _____

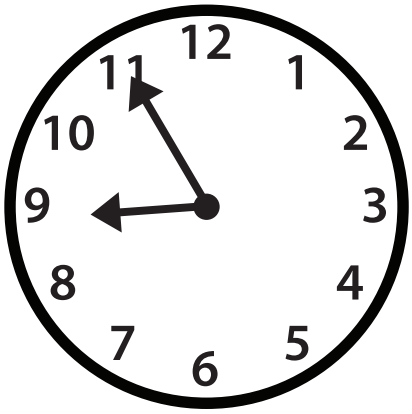

_____ : _____

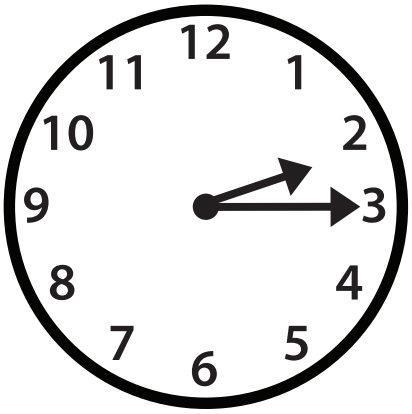

_____ : _____

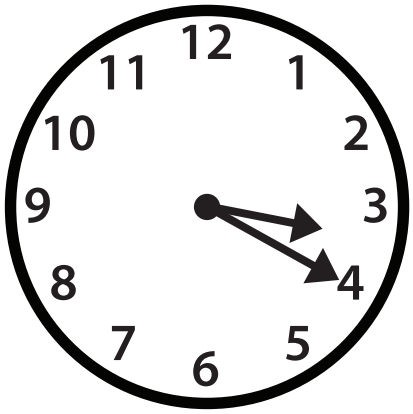

_____ : _____

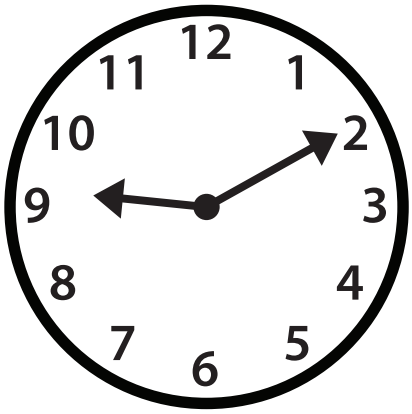

_____ : _____

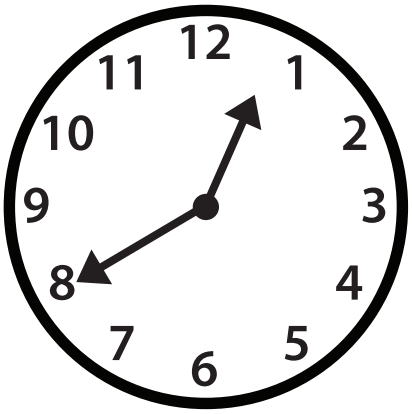

_____ : _____

© ThuVienTiengAnh.Com