Minnie's Farm Visit

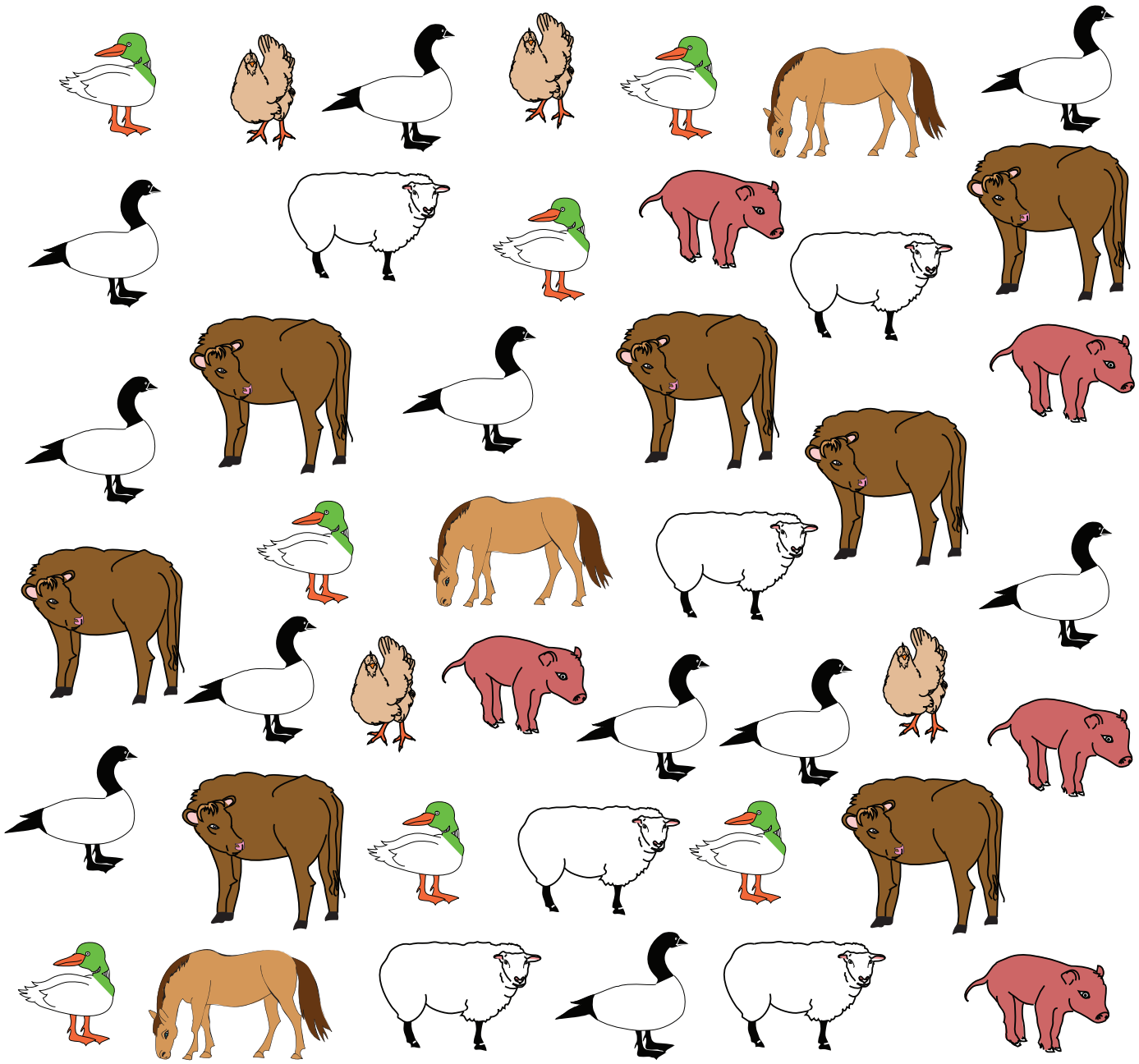

Minnie visited her grandfather's farm and saw lots of different farm animals. Can you help her record what she found? Use the chart on the next page to organize your data. Record the farm animal totals using tally marks. The first farm animal has been done for you.

© ThuVienTiengAnh.Com

Minnie's Farm Visit

Sheep	𝍸 I
Cows	
Ducks	
Hens	

Geese	
Pigs	
Horses	

Now it is time to count your tallies! Answer the questions below using a number.

1. How many cows?

2. How many chickens?

3. How many more pigs than horses?

4. How many birds altogether?

5. Which two farm animals have the same totals?

© ThuVienTiengAnh.Com