How Tall Are They?

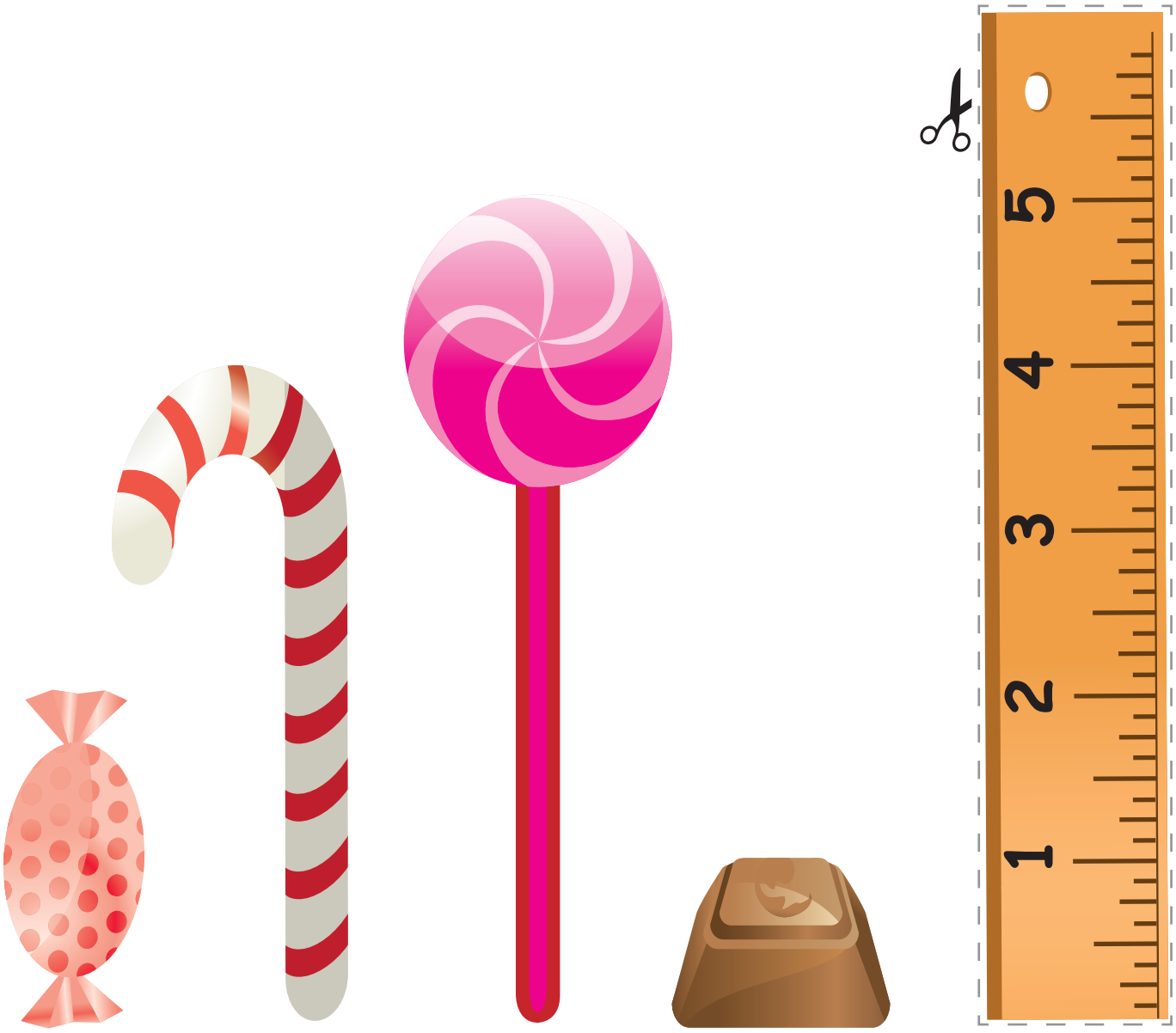

Cut out the ruler, measure each piece of candy, then write how many inches tall it is.

2

© ThuVienTiengAnh.Com