How Many Are Left?

Subtract the crossed out pictures
and write the number in the box.

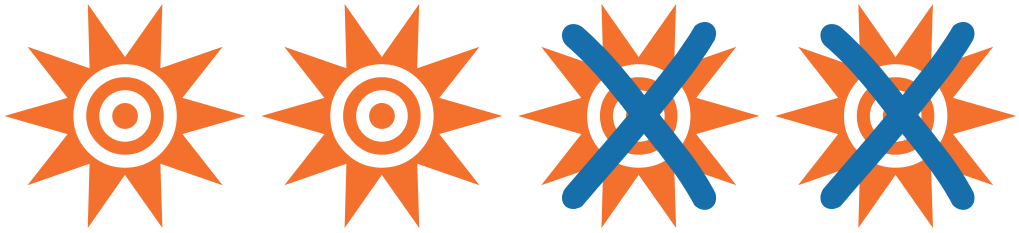

$$\begin{array}{r} 4 \\ -2 \\ \hline \end{array}$$

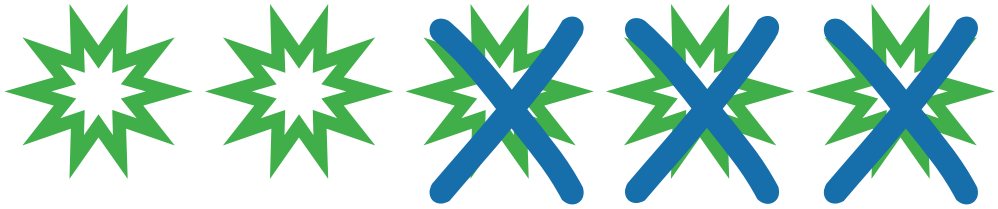

$$\begin{array}{r} 5 \\ -3 \\ \hline \end{array}$$

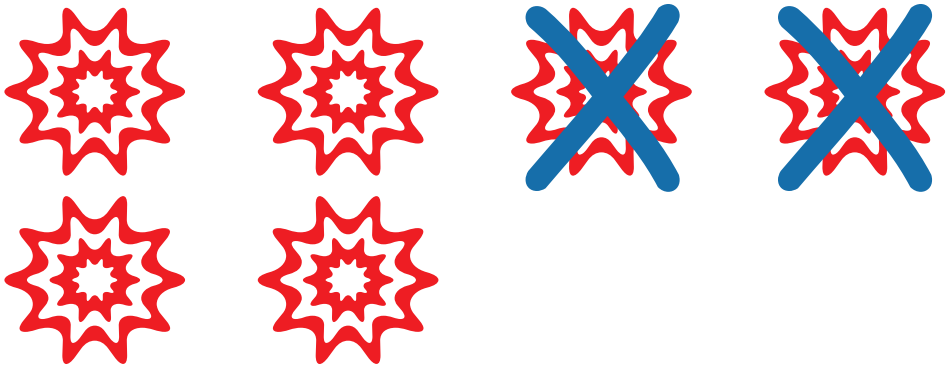

$$\begin{array}{r} 6 \\ -2 \\ \hline \end{array}$$

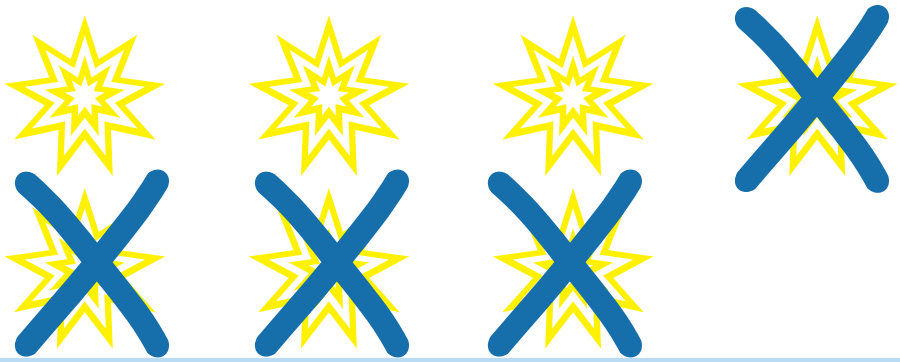

$$\begin{array}{r} 7 \\ -4 \\ \hline \end{array}$$

© ThuVienTiengAnh.Com