Name _____ Date _____

Subtracting Three – Digit Numbers on an Open Number Line #1

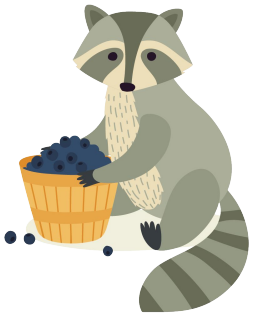

Find each difference using the number line.

316 – 200 = ☐	←——→
782 – 550 = ☐	←——→
899 – 126 = ☐	←——→
690 – 387 = ☐	←——→
919 – 495 = ☐	←——→

© ThuVienTiengAnh.Com