Vehicle Subtraction

- Count all the objects in the group.
- Cross out 5 objects in each group to show how many you are subtracting.
- Count how many are left and write the answer.

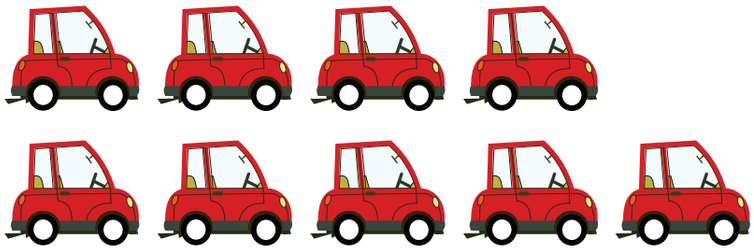

9 − 5 = _ _ _ _

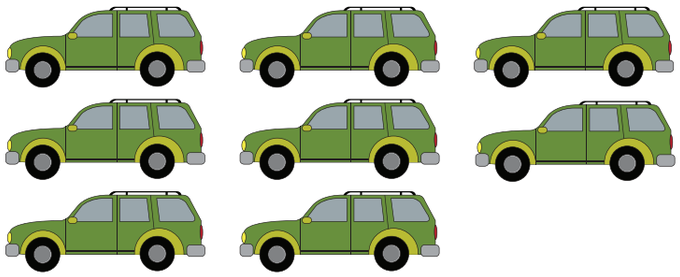

8 − 5 = _ _ _ _

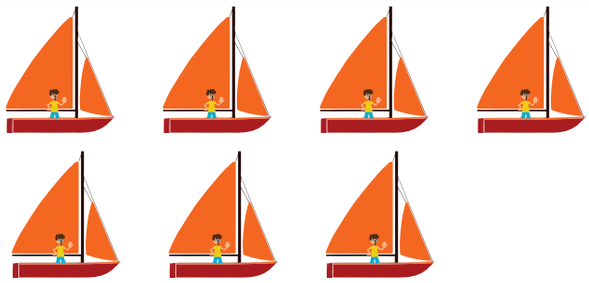

7 − 5 = _ _ _ _

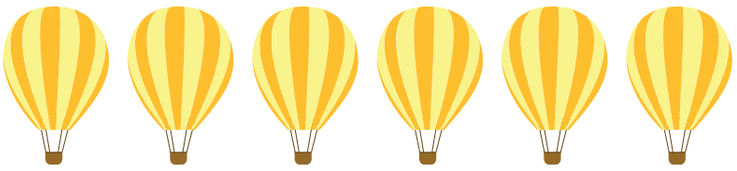

6 − 5 = _ _ _ _

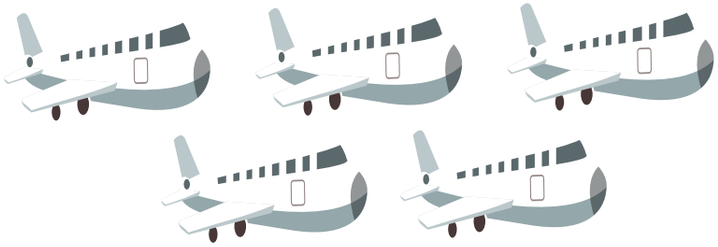

5 − 5 = _ _ _ _

© ThuVienTiengAnh.Com