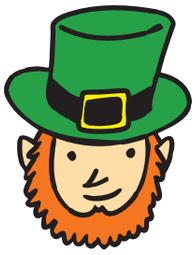

# St. Patrick's Day
# Subtraction

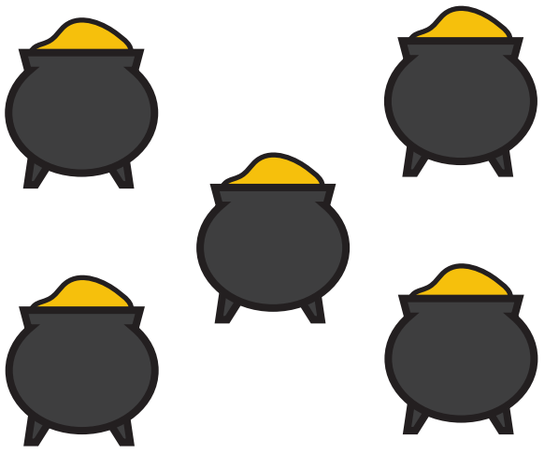

Count the St. Patrick's Day items below. Then cross out the number of items to subtract them. How many are there? Write the total in the box.

**5 - 4 =** ___

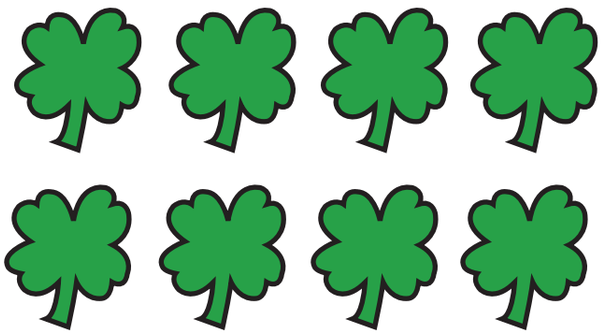

**8 - 5 =** ___

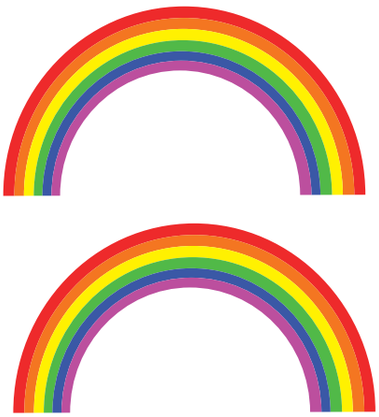

**2 - 1 =** ___

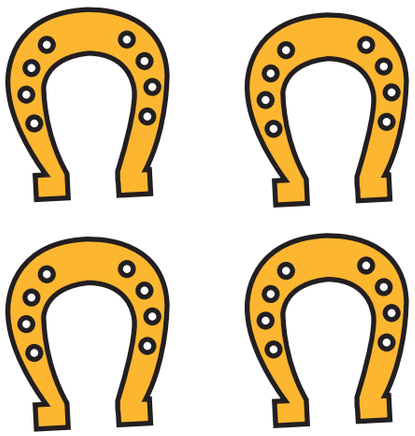

**4 - 2 =** ___

© ThuVienTiengAnh.Com