Name: _____ Date: _____

Spring Math Assessment: **Graphing**

Directions:

1. Cut out the animals and glue each into their matching column.

2. Which column has the most?

3. Which column has the least?

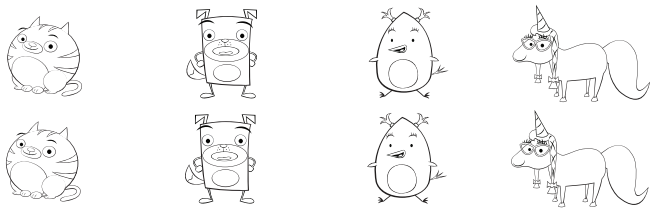

1. 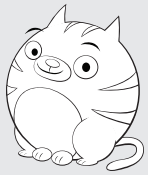	2. 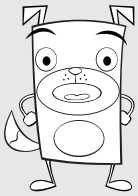	3. 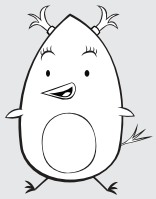	4. 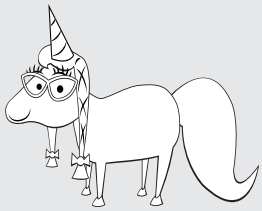

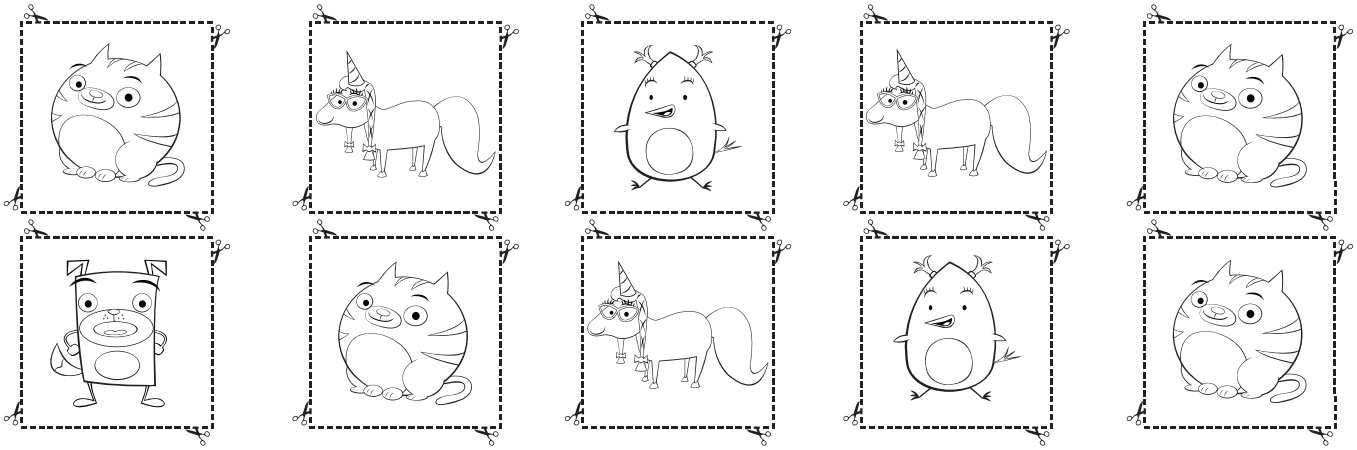

© ThuVienTiengAnh.Com