Name: _____ Date: _____

Spring Math Assessment:
Addition within 20

Solve the addition problems.

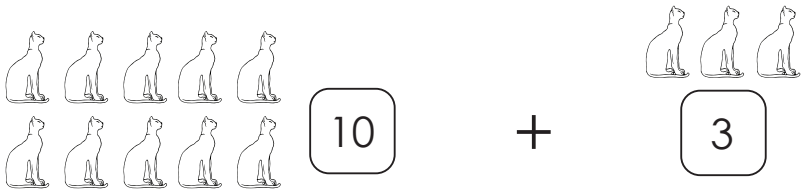

10 + 3 = ☐

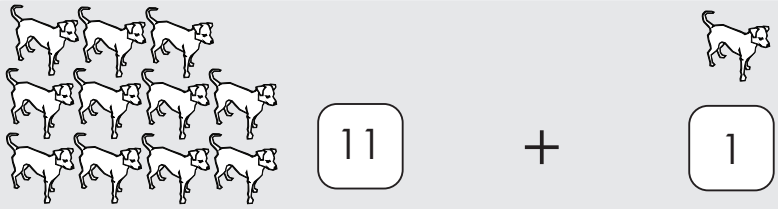

11 + 1 = ☐

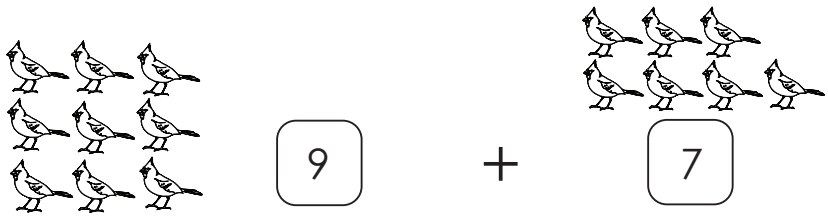

9 + 7 = ☐

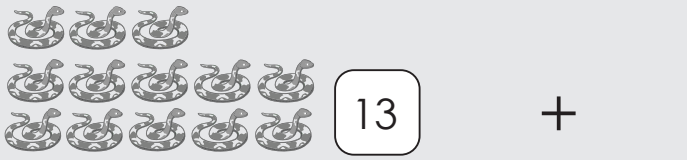

13 + 2 = ☐

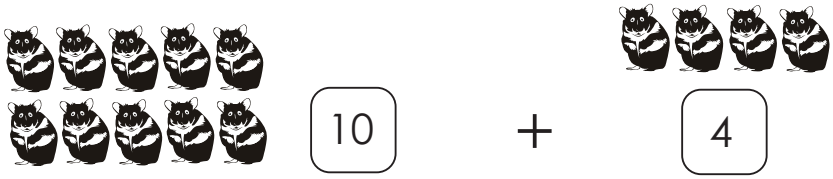

10 + 4 = ☐

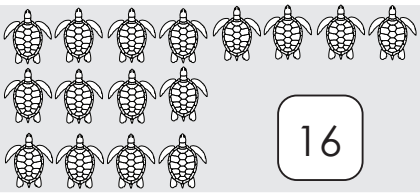

16 + 3 = ☐

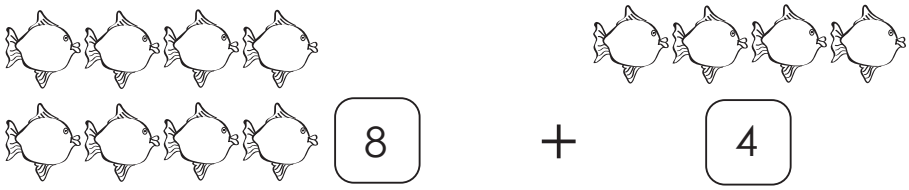

8 + 4 = ☐

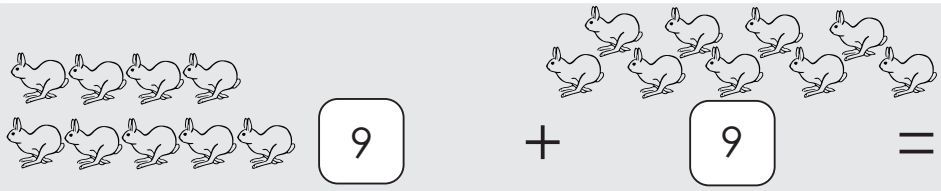

9 + 9 = ☐

© ThuVienTiengAnh.Com