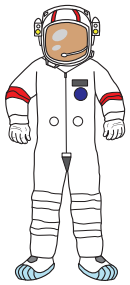

Outer Space Subtraction

Count how many space items are in each box. Now take away the darker pictures. How many are left? Write your answer in the box on the right.

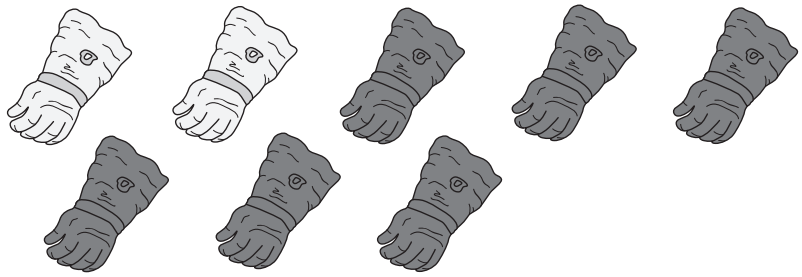	8 - 6 =
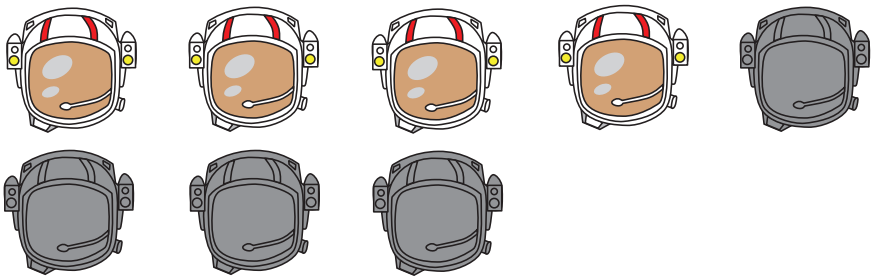	8 - 4 =
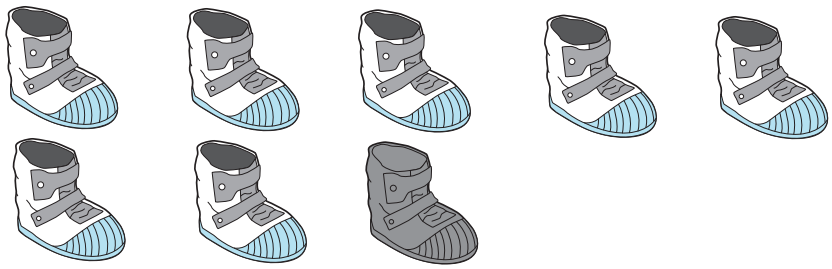	8 - 1 =
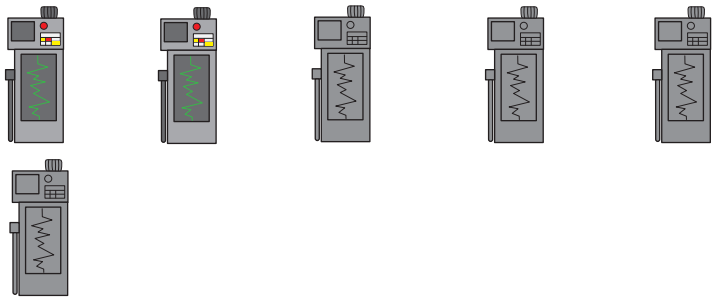	6 - 4 =
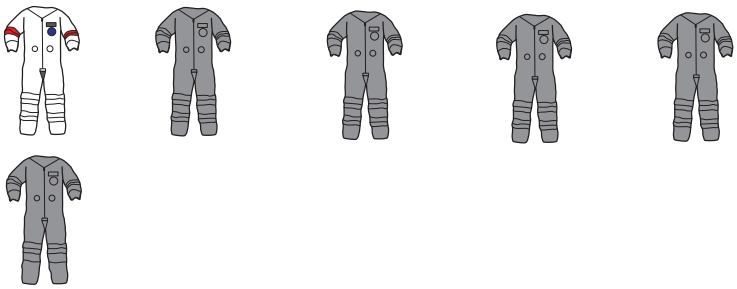	6 - 5 =

© ThuVienTiengAnh.Com