How Many Are Left?

Count how many pictures are in each box.
Trace each **X** to cross out the correct number of pictures. Count how many are left and write the number down.

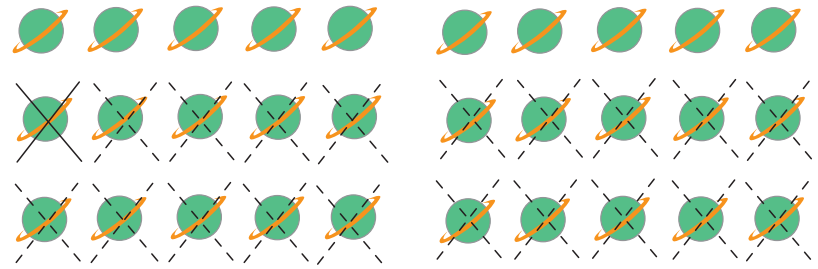	30 - 20 =
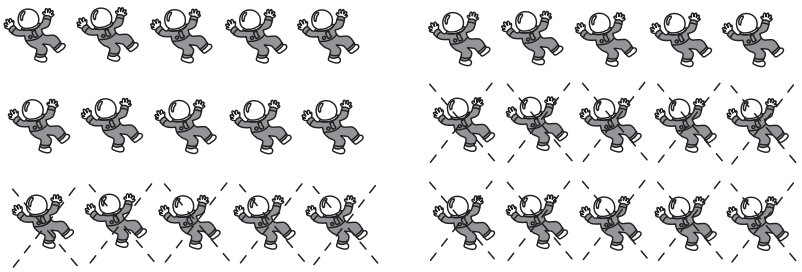	30 - 15 =
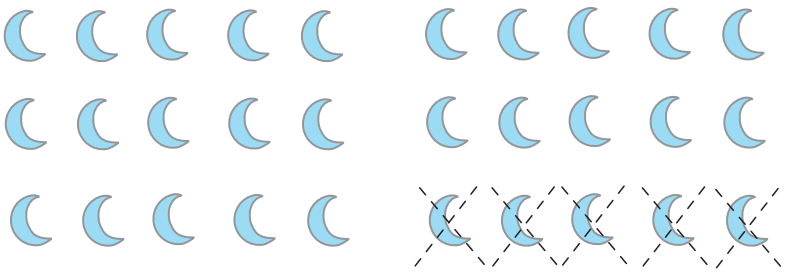	30 - 5 =
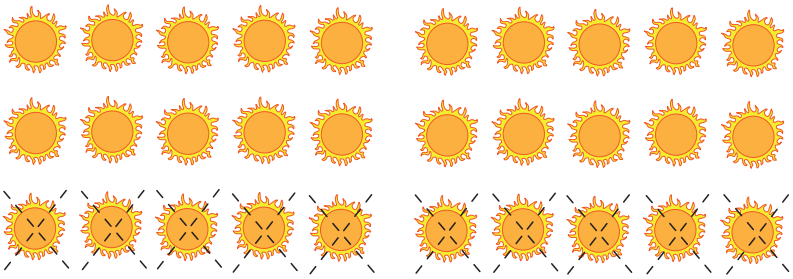	30 - 10 =
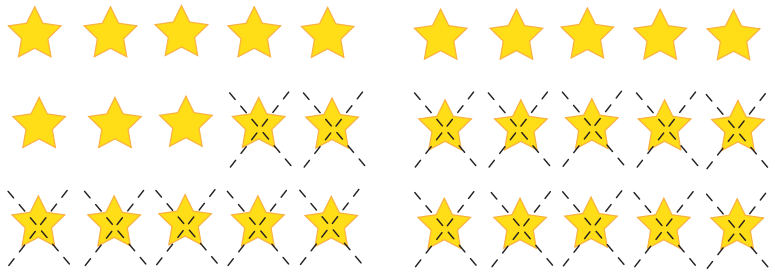	30 - 17 =

© ThuVienTiengAnh.Com