Name: _____ Date: _____

Snowflake Bonds

Directions: Write the missing numbers on the snowflakes to make each number bond true.

1. 5

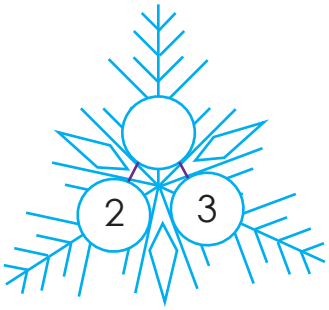

2. 5

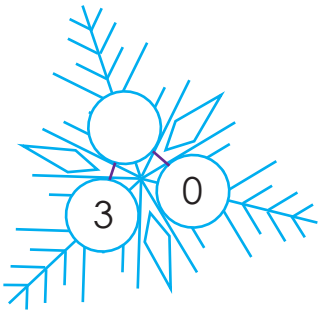

3. 4

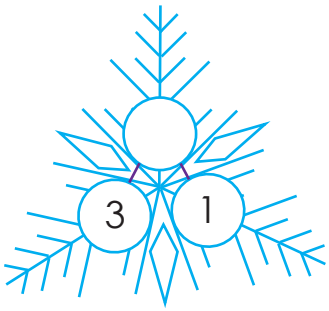

4. 2

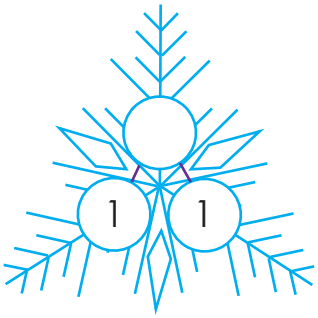

5. 4

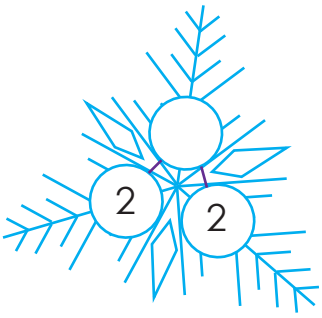

6. 5

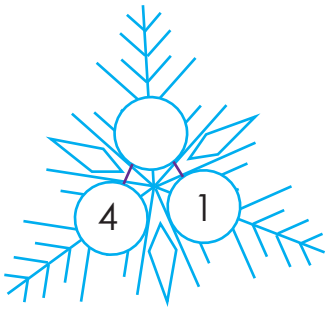

© ThuVienTiengAnh.Com