Name _____ Date _____

SLOPE REVIEW: GRAPHS

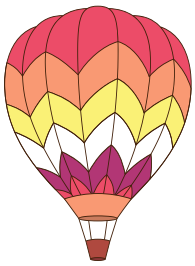

Remember that the slope of a line is equal to the change in *y*, or rise, over the change in *x*, or run. Find the slope of each line below. Simplify your answer and write it as a proper fraction, improper fraction, or integer.

1

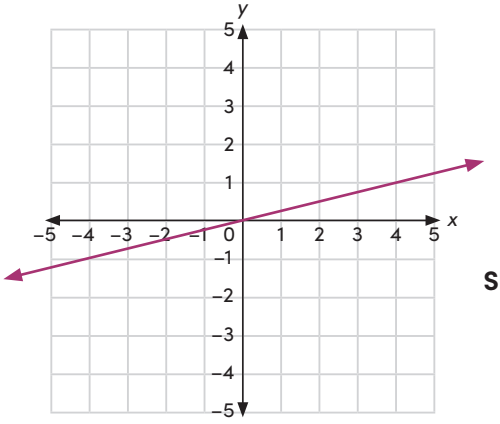

Slope = _____

2

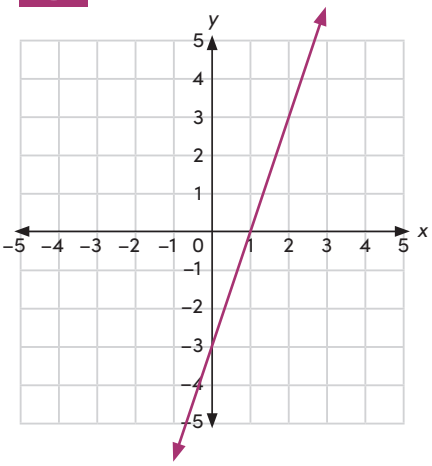

Slope = _____

3

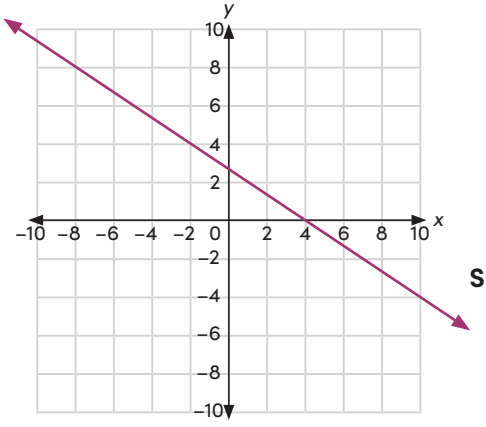

Slope = _____

4

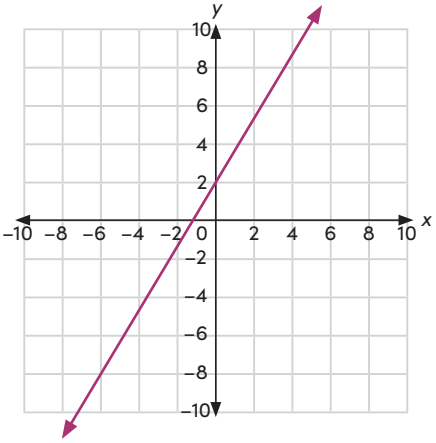

Slope = _____

5

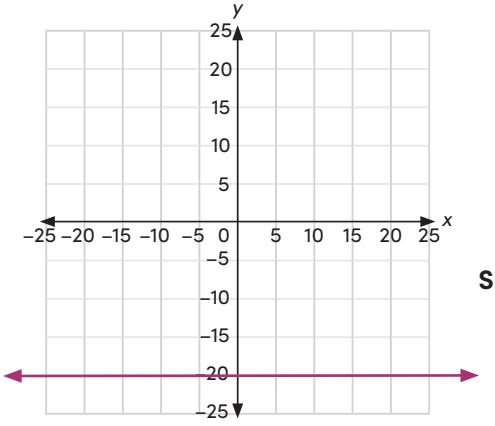

Slope = _____

6

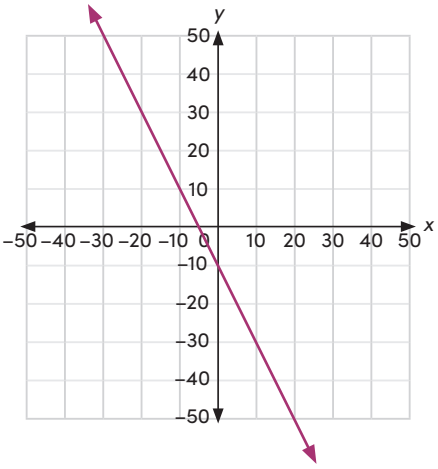

Slope = _____

© ThuVienTiengAnh.Com