SKIP COUNTING PRACTICE

Count by 2s. Write in the missing numbers:

1. 16 ◯ ◯ ◯ 22 ◯

2. ◯ ◯ 30 ◯ ◯

Count by 5s. Write in the missing numbers:

3. 25 ◯ ◯ ◯ 45

4. ◯ 55 ◯ ◯ ◯

Count by 10s. Write in the missing numbers:

5. 10 ◯ 30 ◯ ◯

6. ◯ ◯ ◯ 90 ◯

© ThuVienTiengAnh.Com