WHICH SHARK IS THE LONGEST?

Number each shark from longest to shortest.

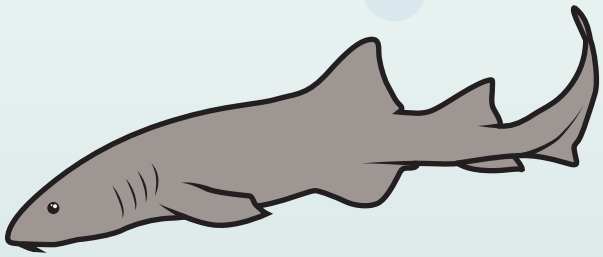

NURSE SHARK _____

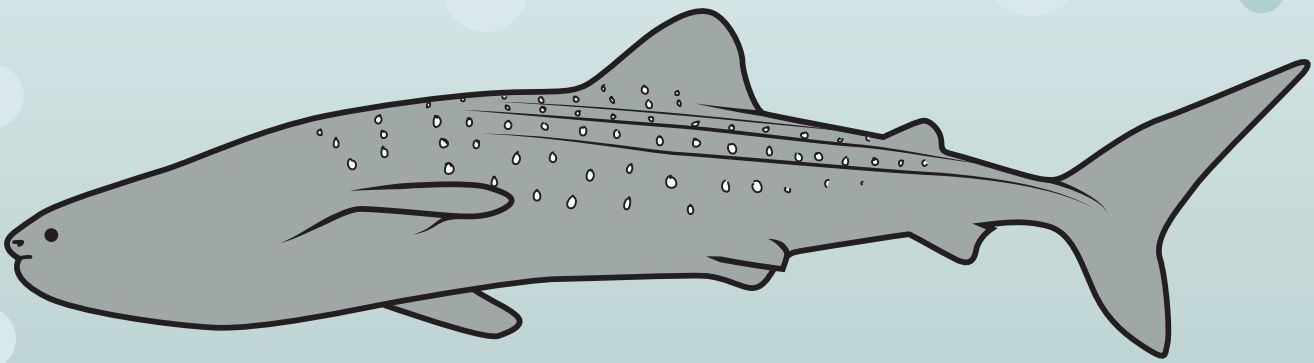

WHALE SHARK _____

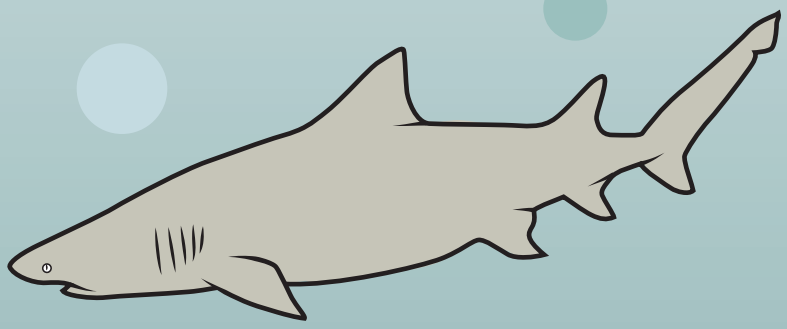

LEMON SHARK _____

© ThuVienTiengAnh.Com