
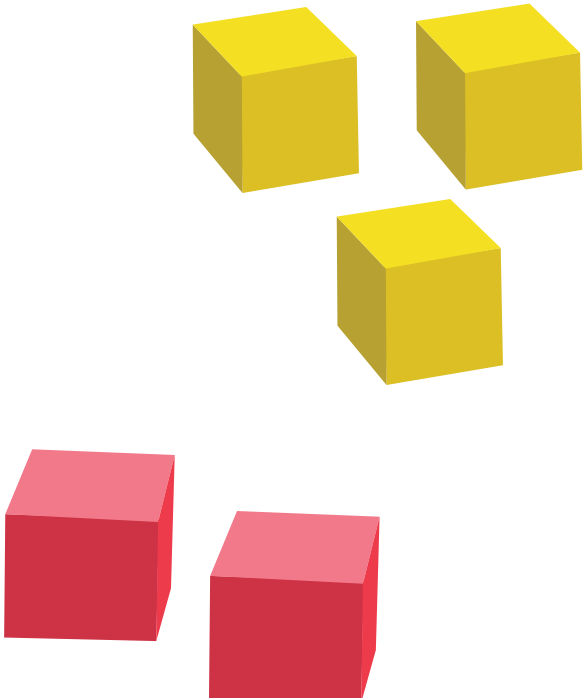
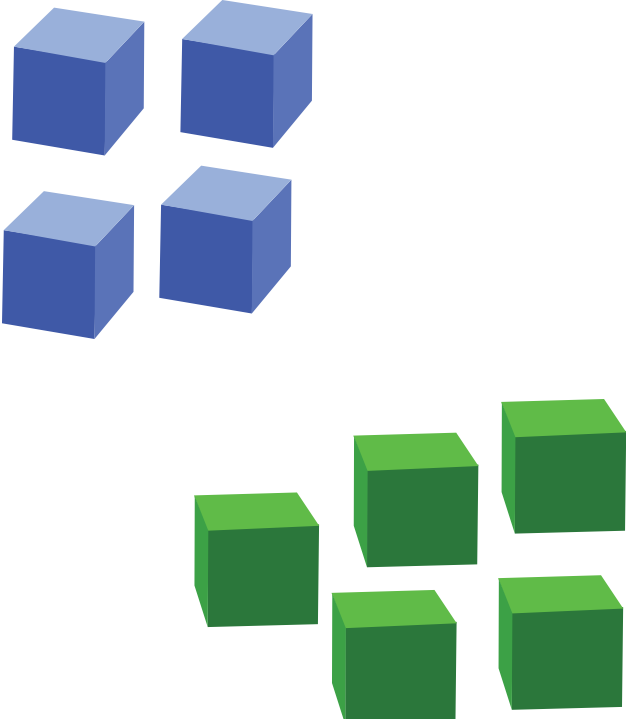



More or Less?

Look at the shapes in each box,
and circle the group that has more.

 <p>A group of 3 green spheres and a group of 5 orange spheres.</p>	 <p>A group of 3 yellow cubes and a group of 2 red cubes.</p>
 <p>A group of 4 blue cubes and a group of 6 green cubes.</p>	 <p>A group of 5 yellow spheres and a group of 7 blue spheres.</p>