Food Measuring

Use a ruler to find the exact measurements. Then estimate and round to the nearest whole number.

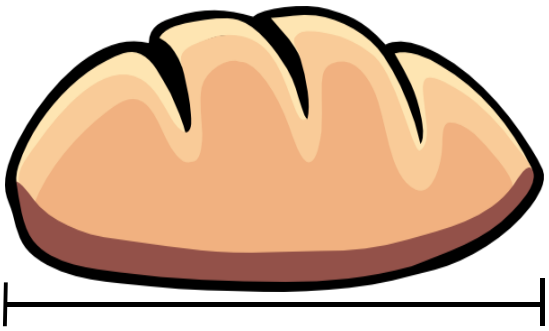

A. How long is the loaf of bread?

Inches		Centimeters	
Exact	Estimate	Exact	Estimate

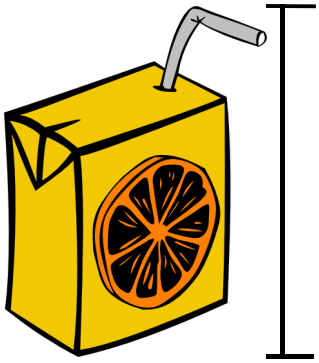

A. How tall is the juice box?

Inches		Centimeters	
Exact	Estimate	Exact	Estimate

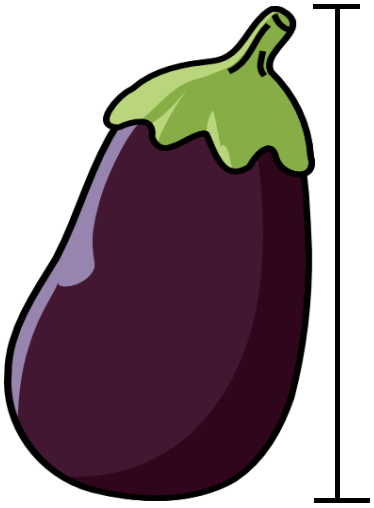

A. How tall is the eggplant?

Inches		Centimeters	
Exact	Estimate	Exact	Estimate

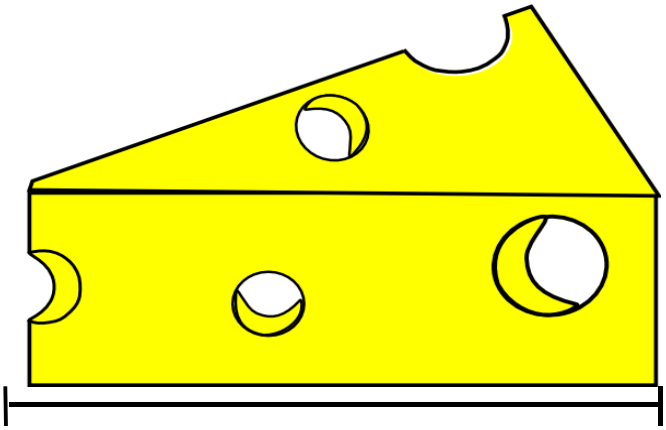

A. How long is the piece of cheese?

Inches		Centimeters	
Exact	Estimate	Exact	Estimate

© ThuVienTiengAnh.Com