Name _____ Date _____

Which Is Taller?

Order each item by writing a number in each of the the blank spaces.
Write **1** next to the shortest item in each row. Write **3** next to the tallest item.

Example:

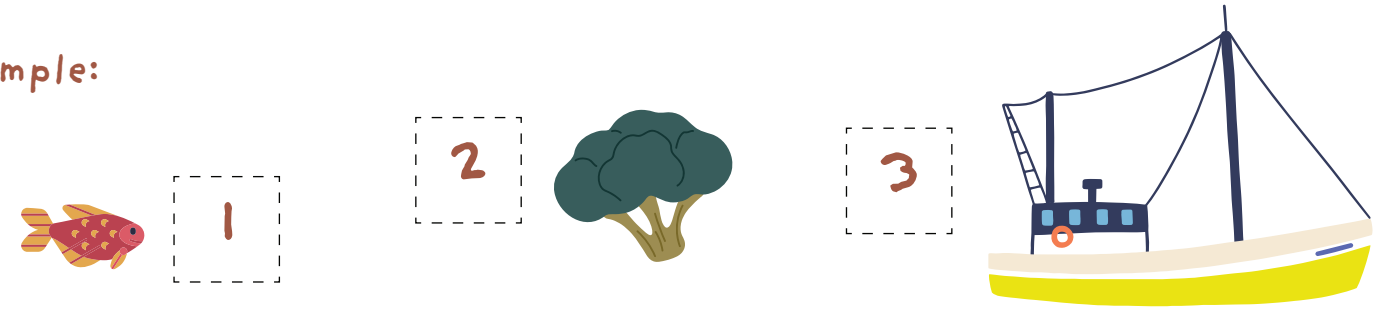

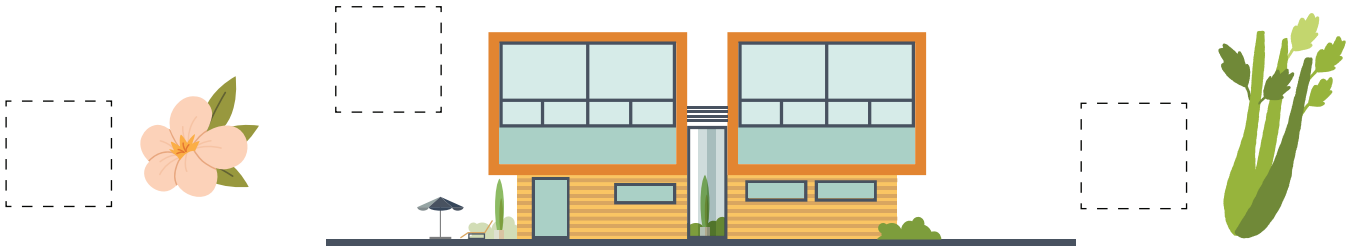

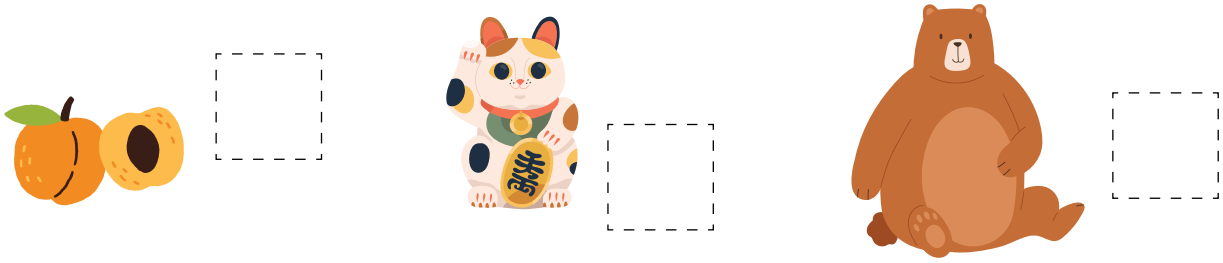

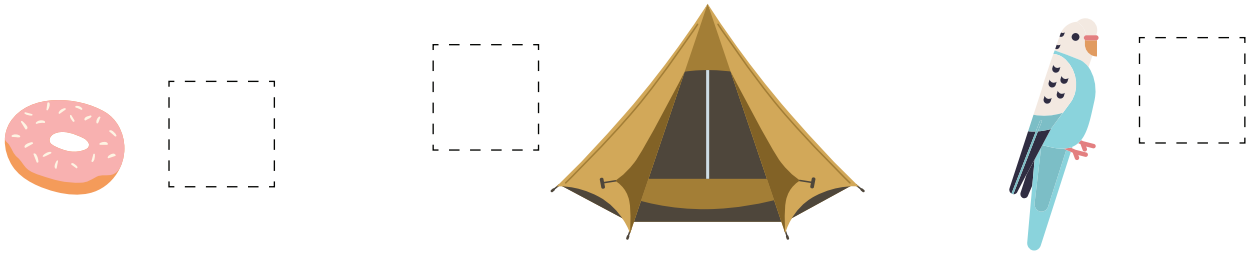

Challenge! Draw an object that you think is taller than the one shown.

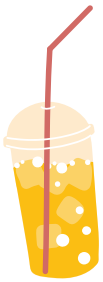

© ThuVienTiengAnh.Com