Name _____ Date _____

Which Is Longer?

Order each item by writing a number in each of the the blank spaces.
Write **1** next to the shortest item in each row. Write **3** next to the longest item.

Example:

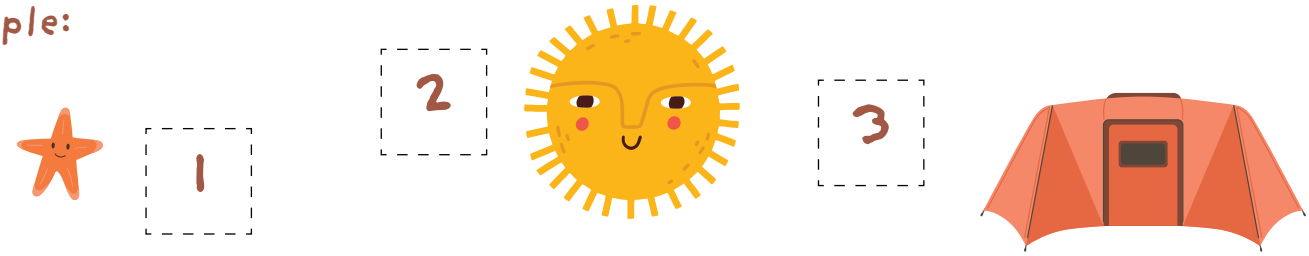

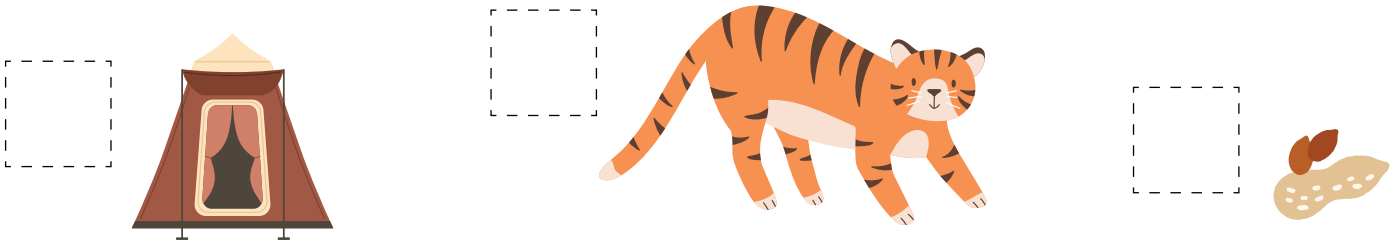

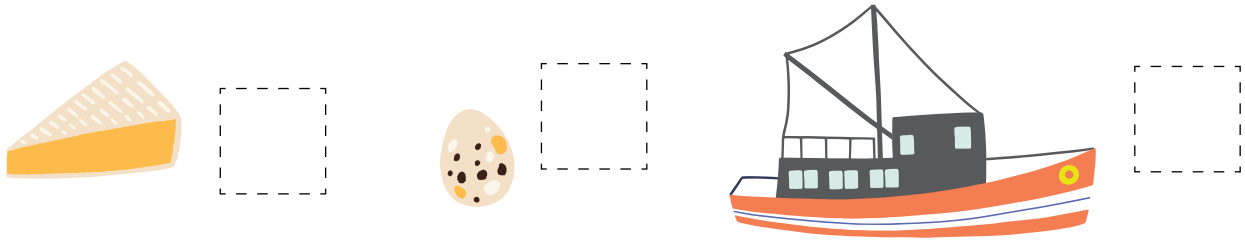

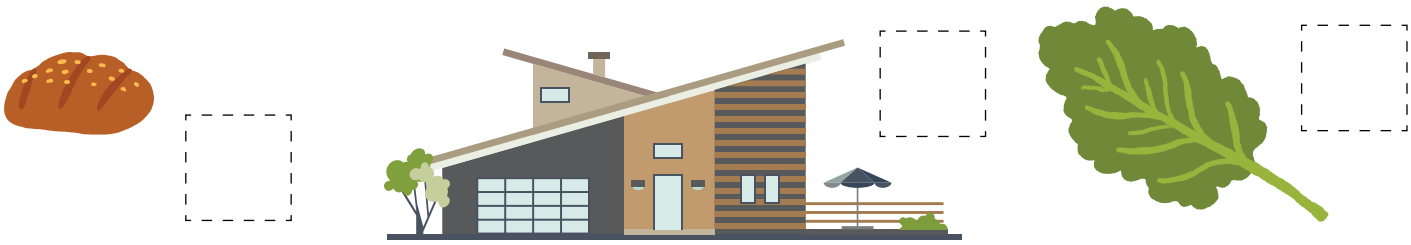

Challenge! Draw an object that you think is longer than the one shown.

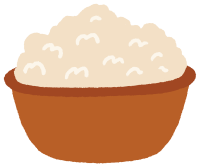

© ThuVienTiengAnh.Com