PIRATE MATH

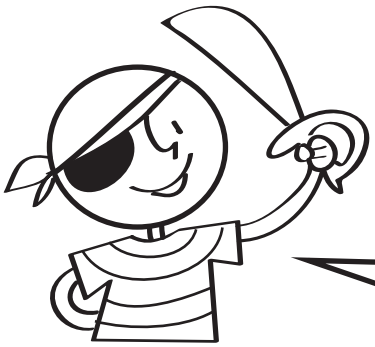

AHOY! I'm Pirate Billy. Will you help me count up my treasure? It's easy! How many of each picture do you see? Add them up and write the number in the box.

3 + 1 =

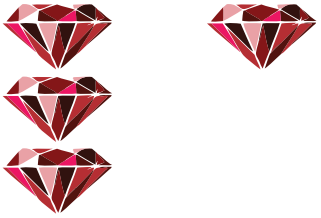

4 + 2 =

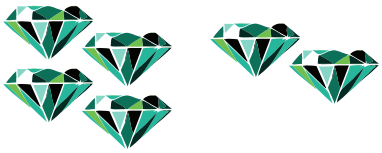

5 + 3 =

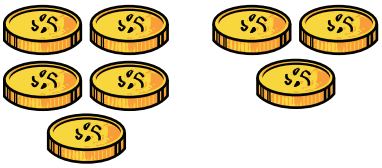

5 + 4 =

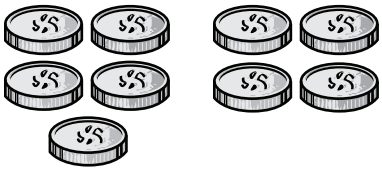

8 + 2 =

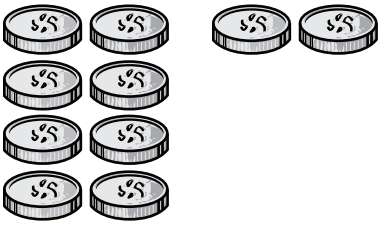

4 + 3 =

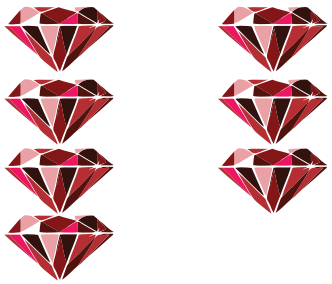

6 + 4 =

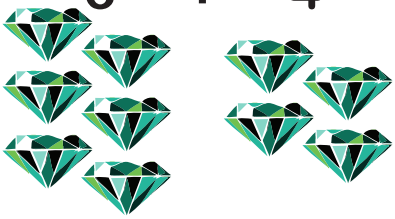

5 + 5 =

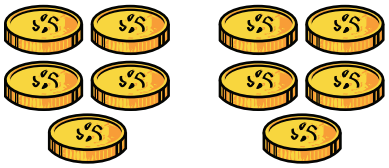

© ThuVienTiengAnh.Com