Pet Store Pie Graphs

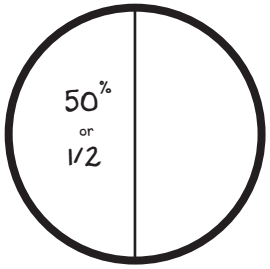

$\frac{1}{2}$ $\frac{\text{1 full part}}{\text{split into 2 parts}}$

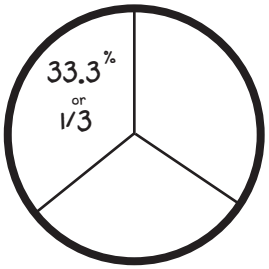

$\frac{1}{3}$ $\frac{\text{1 full part}}{\text{split into 3 parts}}$

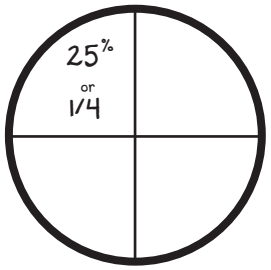

$\frac{1}{4}$ $\frac{\text{1 full part}}{\text{split into 4 parts}}$

For each pie graph below, label the percentage of animals sold at the pet store.

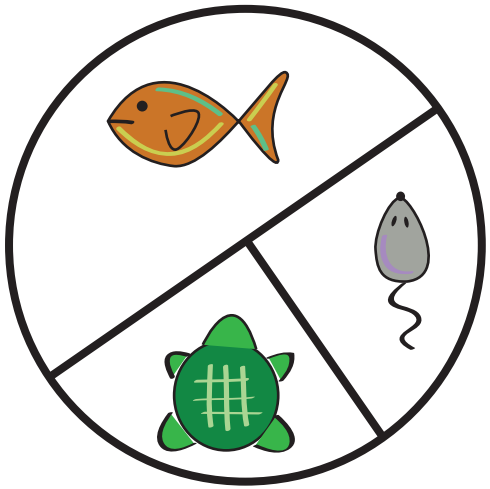

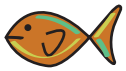

% _____

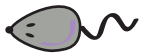

% _____

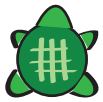

% _____

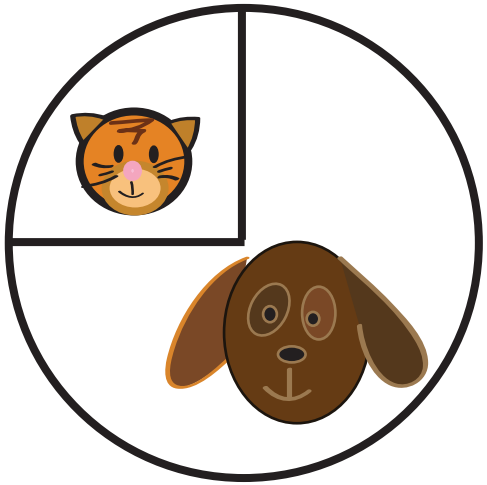

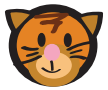

% _____

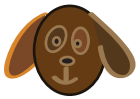

% _____

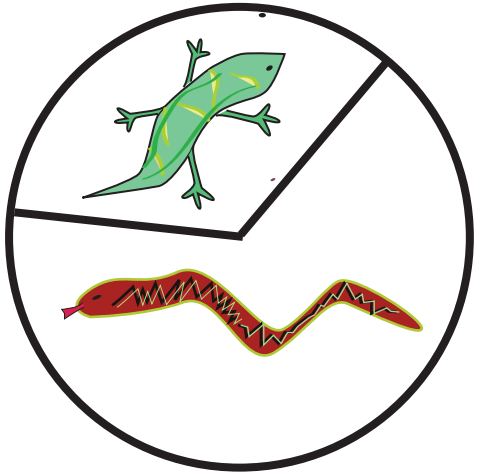

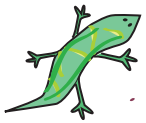

% _____

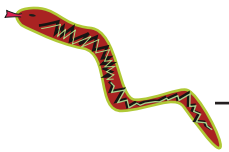

% _____

© ThuVienTiengAnh.Com