PERIMETER MATCH

Find the ***perimeter*** of each rectangle, then draw at least 2 rectangles that have the same perimeter.

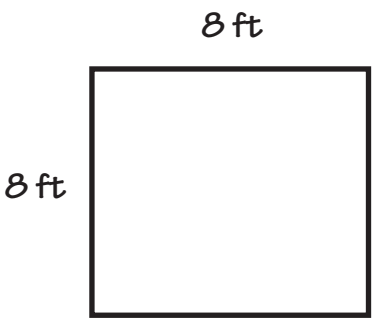

32 ft

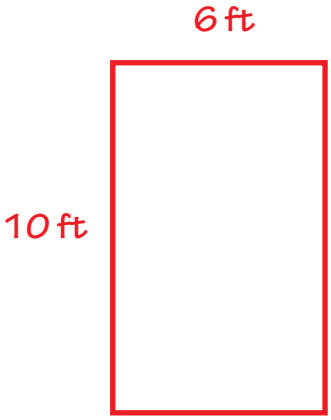

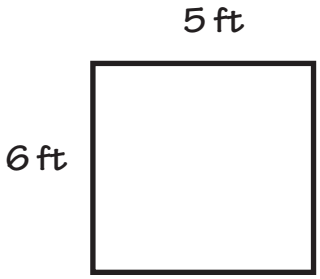

_____

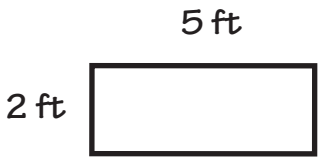

_____

© ThuVienTiengAnh.Com