Name _____ Date _____

Party Favors!

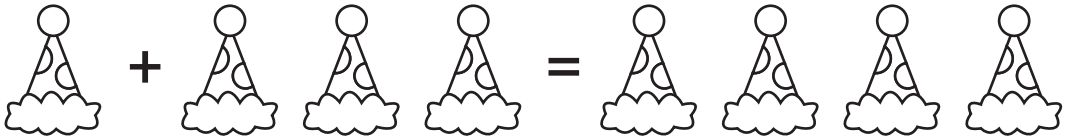

When we add, we bring two or more numbers or things together to make a total.

1 + **3** = **4**

Directions: Patty is having a party with some friends. Add up the balloons. Write the answer on the line.

Patty blew up 3 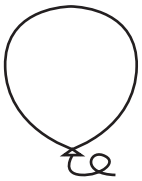 .

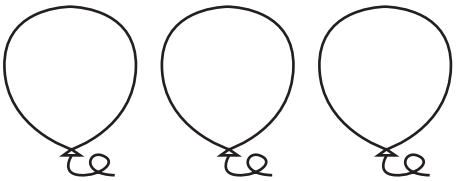

Patty's mom blew up 2 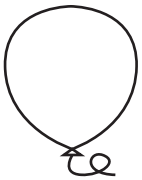 .

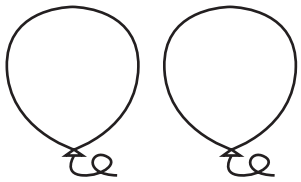

How many 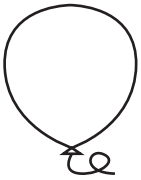 in all?

_____

_ _ _ _ _

_____

Patty made 2 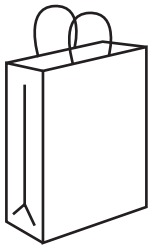 .

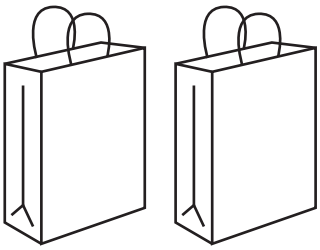

Patty's mom made 4 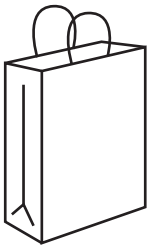 .

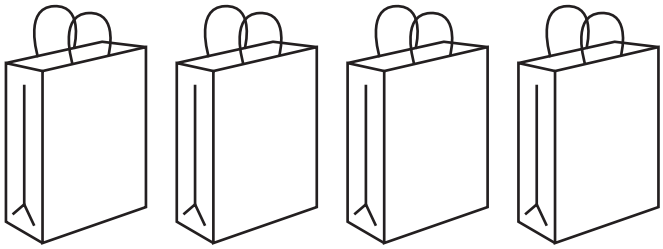

How many 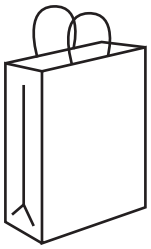 in all?

_____

_ _ _ _ _

_____

© ThuVienTiengAnh.Com