How Many Are Left?

Count how many pictures are in each box.
Trace each **X** to cross out the correct number of pictures. Count how many are left and write the number down.

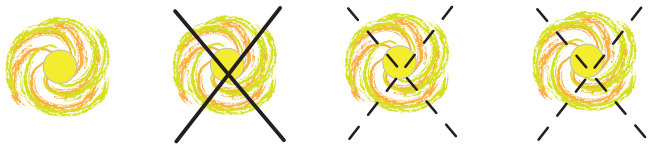	4 - 3 =
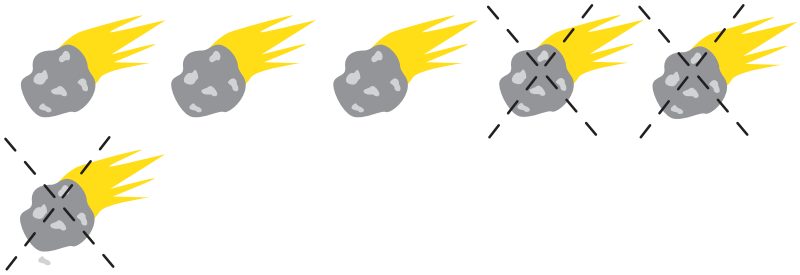	6 - 3 =
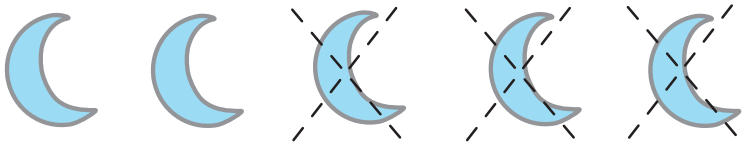	5 - 3 =
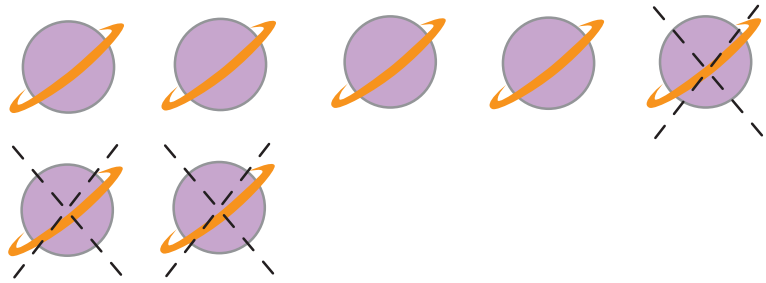	7 - 3 =
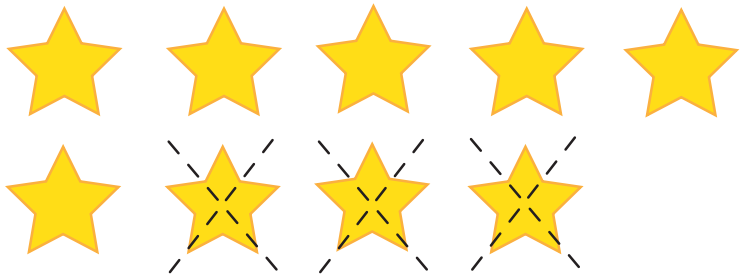	9 - 3 =

© ThuVienTiengAnh.Com