Name:_____ Date:_____

NUMBER WRITING CHECK-IN

Write the number on the line that matches the number of objects.

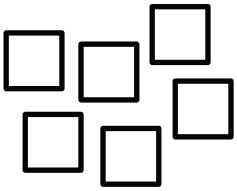

_____

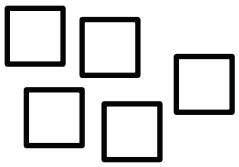

_____

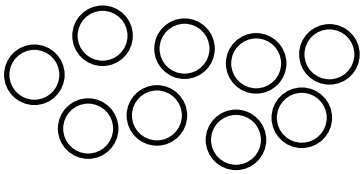

_____

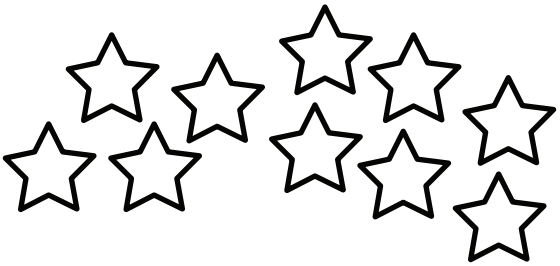

_____

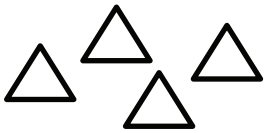

_____

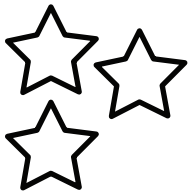

_____

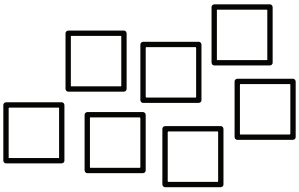

_____

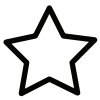

_____

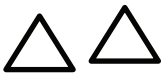

_____

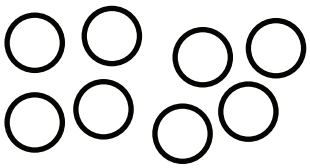

_____

© ThuVienTiengAnh.Com