MIXED REVIEW MULTI-STEP PROBLEMS USING A NUMBER LINE

Directions: Read each problem. Use the provided number lines to solve the problems. Then write a number sentence to match the problem.

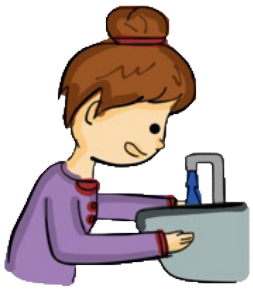

1.

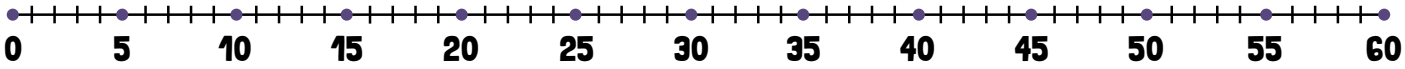

Emma was running on the playground. She started at the slide and ran 19 yards to the swings. Then, she ran another 16 yards to the see-saw. Finally, she ran 13 yards to the water fountain and stopped to have a drink. How far did Emma run?

Number sentence _____

Emma ran _____ **yards.**

2.

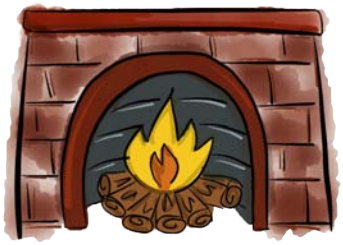

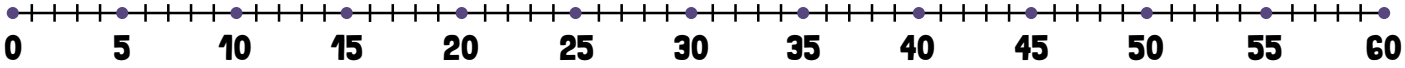

Larry is chopping wood for his fireplace. He started with a log that was 60 inches long. He chopped off 23 inches and tried to put the log in his fireplace but it was too long. Larry chopped another 18 inches off the log to make it fit into his fireplace. How long is the log now?

Number sentence _____

Larry's log is _____ **inches long.**

© ThuVienTiengAnh.Com

3

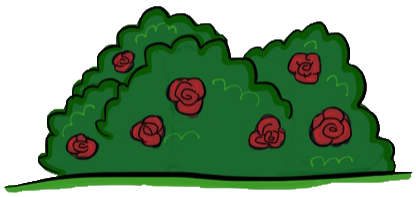

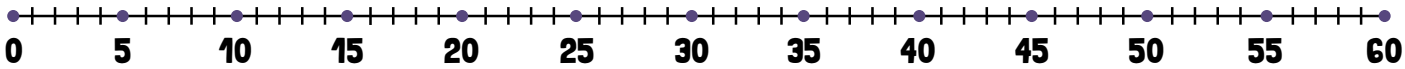

Martha planted a rosebush that was 38 centimeters tall. Over the course of a month, the rosebush grew 18 centimeters. Martha then trimmed the rose off the top of the rosebush making it 7 centimeters shorter. How tall is the rosebush now?

Number sentence _____

Martha's rosebush is _____ **centimeters tall now.**

4

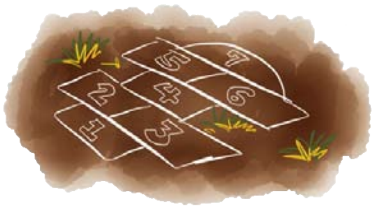

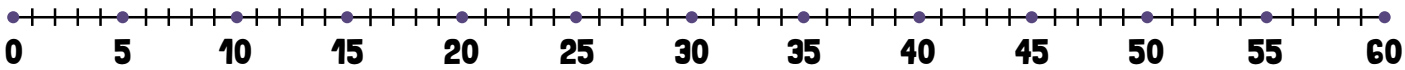

Sara was playing hopscotch. The hopscotch grid is 60 inches long. If Sara moved forward 14 inches in one hop, and in another hop moved another 12 inches ahead, how much farther does she have to go to get to the other end of the hopscotch?

Number sentence _____

Sara has _____ **inches left of the hopscotch frame.**

© ThuVienTiengAnh.Com