Kindergarten

Data & Counting

Fewer vs. More

Look at the sweets below and write down how many there are in the space. Answer the questions below by drawing circles around the word fewer or more.

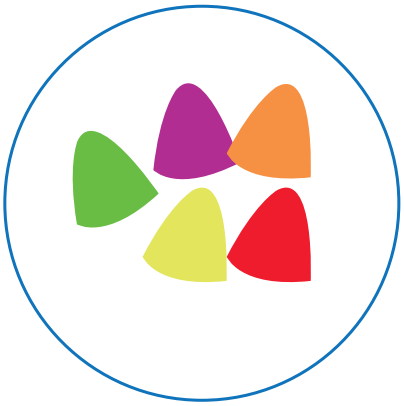

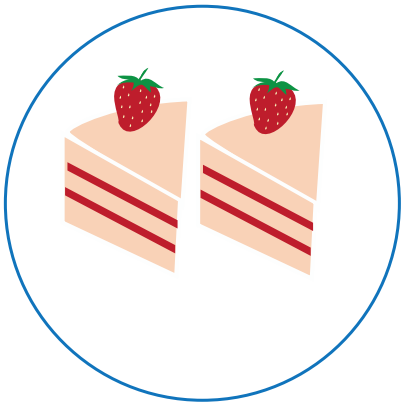

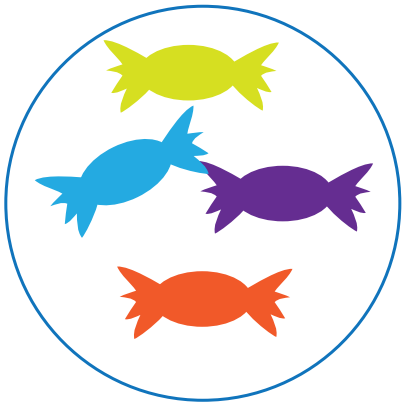

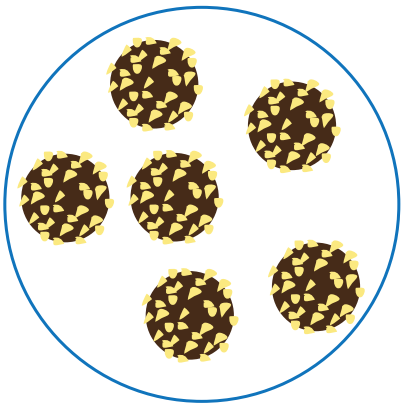

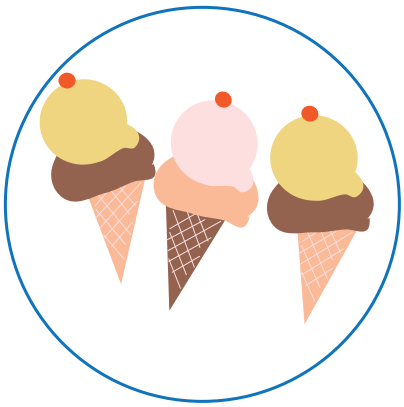

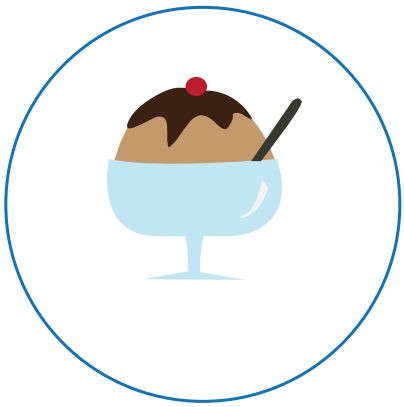

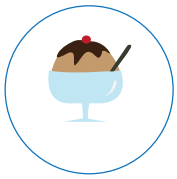

has (fewer/more) than

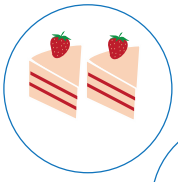

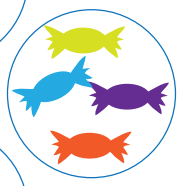

has (fewer/more) than

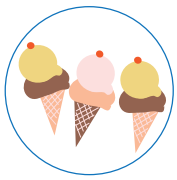

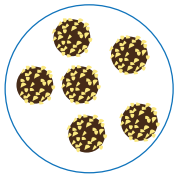

has (fewer/more) than

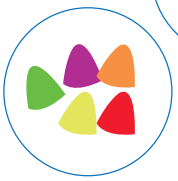

© ThuVienTiengAnh.Com