Monster Money

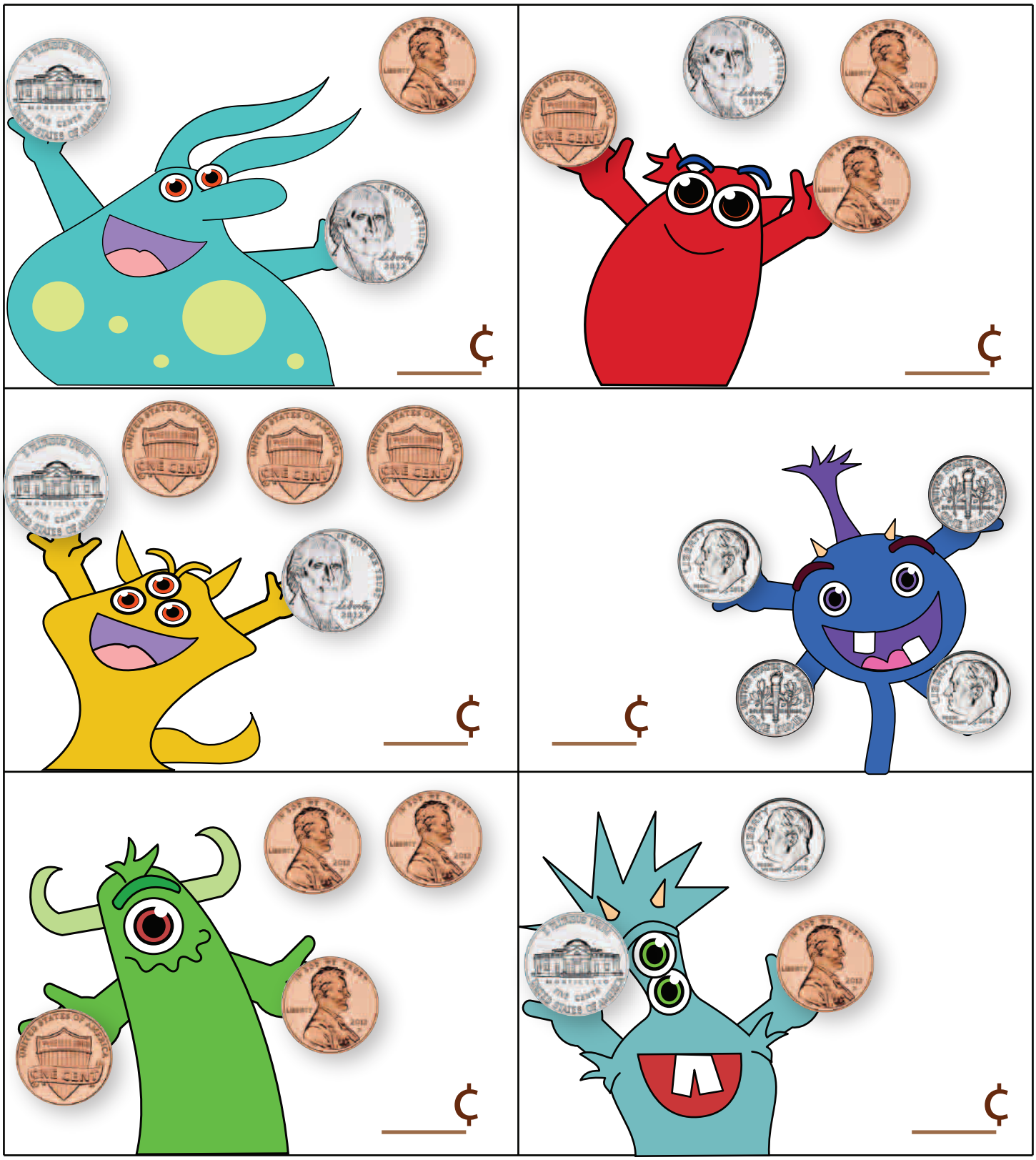

Grandma monster gave everyone their allowance. Can you figure out which monster got the most money? Write each monster's total in the blank space.

© ThuVienTiengAnh.Com