Name _____ Date _____

Money Match: Pennies

A penny is a coin that is worth 1 ¢

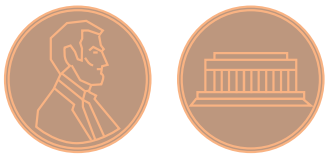

Directions: Draw lines to match the pennies with the amounts.

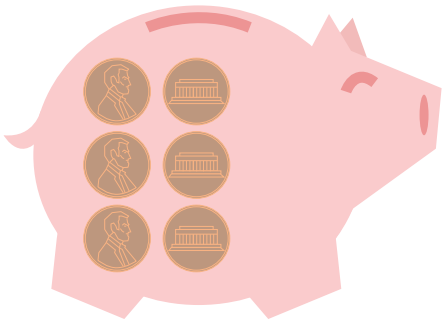

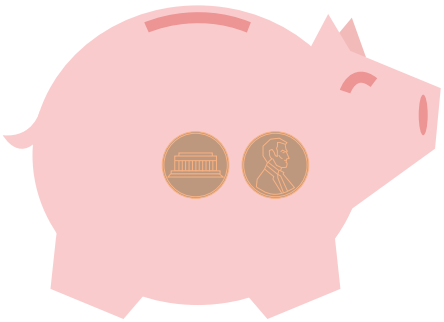

1 ¢

2 ¢

3 ¢

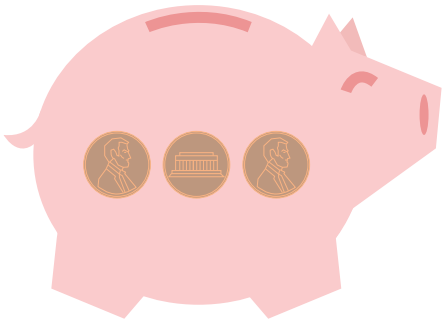

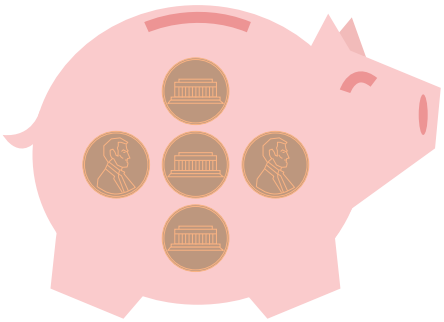

4 ¢

5 ¢

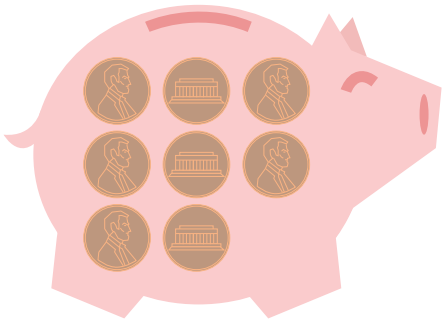

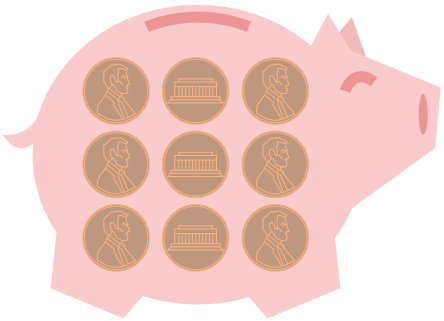

6 ¢

7 ¢

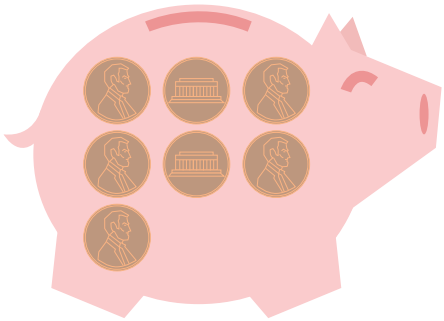

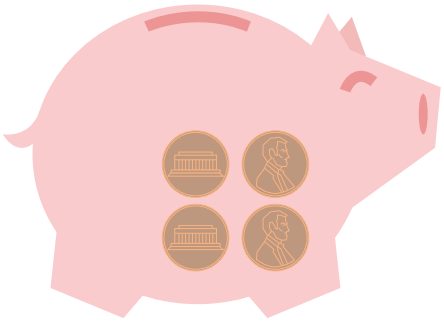

8 ¢

9 ¢

© ThuVienTiengAnh.Com