Money: Dimes and Pennies

Name_____ Date_____

Count the money in each treasure chest. Write the amount.

1.

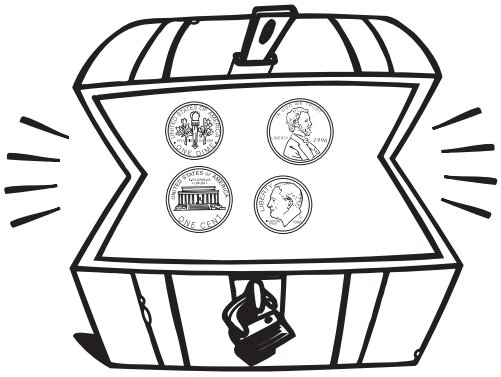

¢

_____

2.

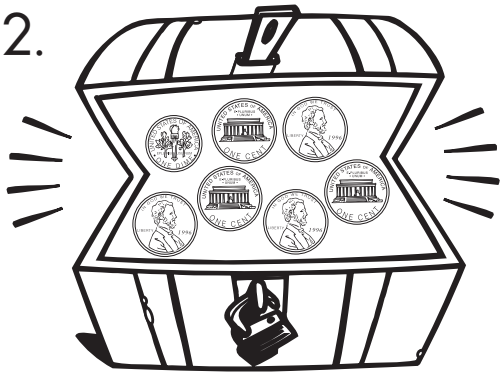

¢

_____

3.

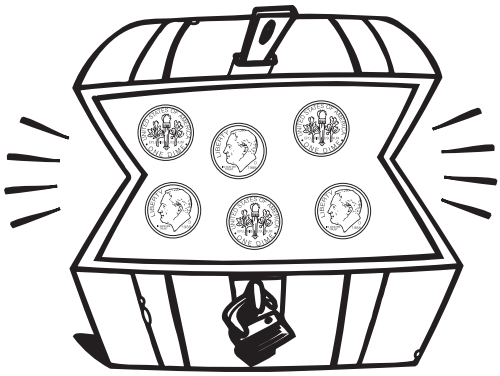

¢

_____

4.

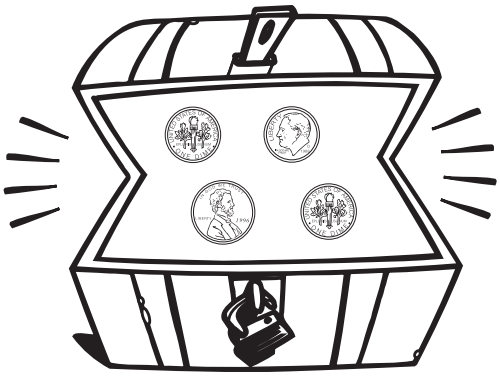

¢

_____

5.

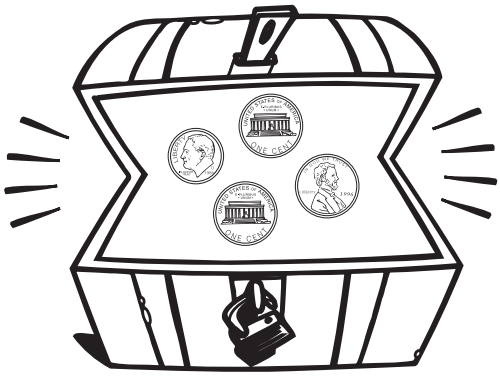

¢

_____

6.

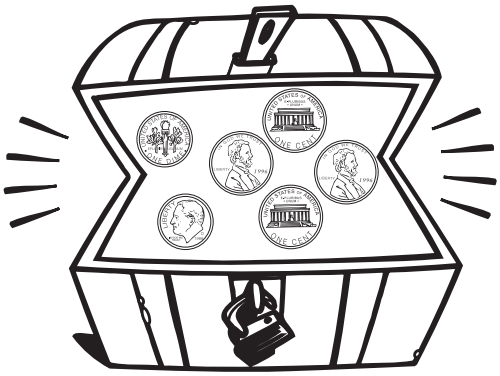

¢

_____

© ThuVienTiengAnh.Com