Money Practice (III)

Name_____ Date_____

Count the money. Write the amount.

1.

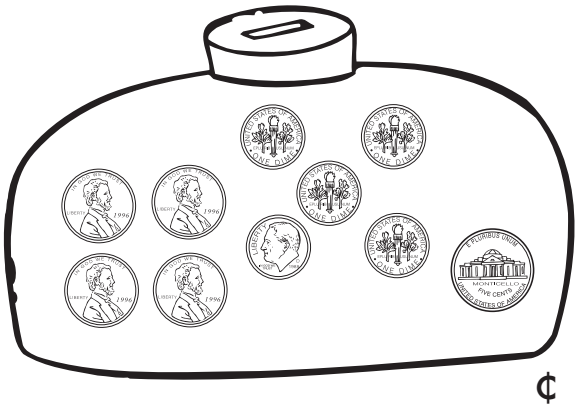

¢

_____

2.

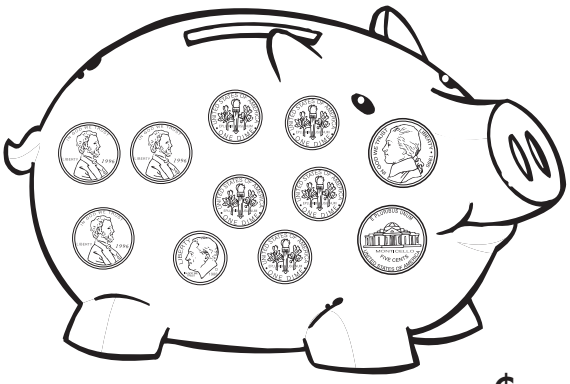

¢

_____

3.

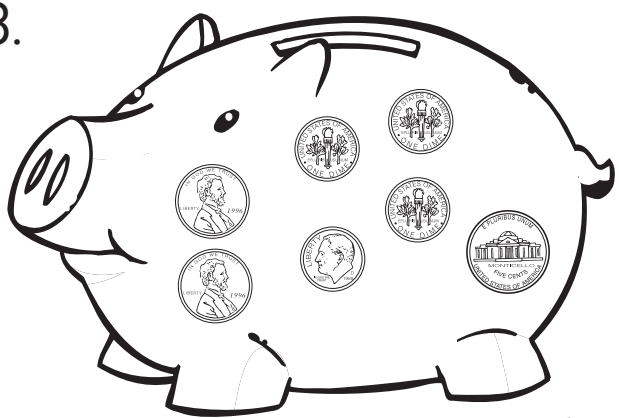

¢

_____

4.

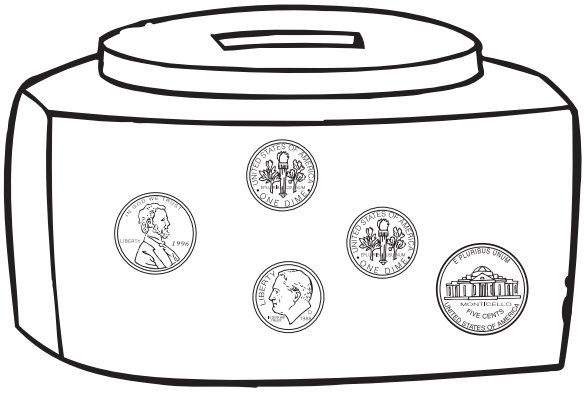

¢

_____

Read the problem. Circle the answer.

5. Bill has 2 dimes, 2 nickels, and 5 pennies. How much money does he have?

35¢ 45¢

6. Kyra has one nickel and two dimes. Lynn has three nickels and eight pennies. Who has more money?

Kyra Lynn

© ThuVienTiengAnh.Com