SKILLS PRACTICE 5

MIXED + IMPROPER FRACTIONS

For each of the following fractions, give them the appropriate label and rewrite them in the alternate form. Show your work.

$\frac{32}{7}$ Improper $32 \div 7 = 4$ R4 $4\frac{4}{7}$	$4\frac{5}{6}$ _____	$\frac{34}{5}$ _____
$1\frac{3}{5}$ _____	$\frac{26}{5}$ _____	$8\frac{1}{3}$ _____
$\frac{11}{2}$ _____	$7\frac{2}{3}$ _____	$\frac{12}{7}$ _____

© ThuVienTiengAnh.Com