Name _____ Date _____

Missing Numbers: 95-100

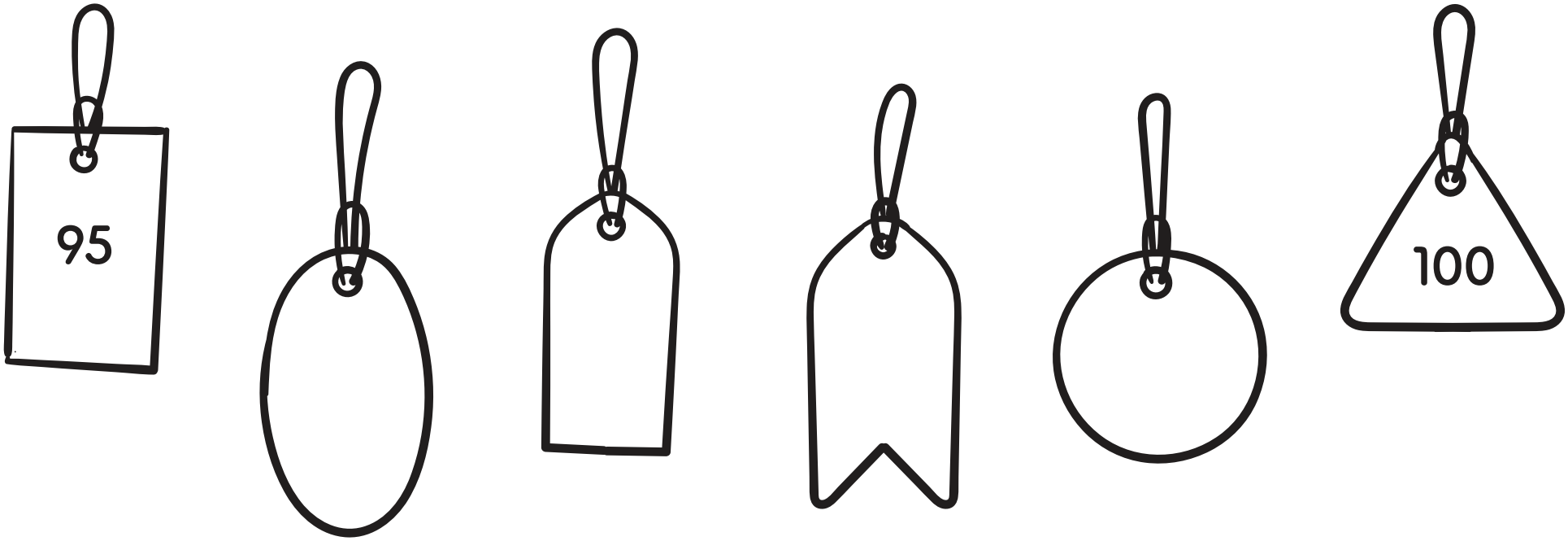

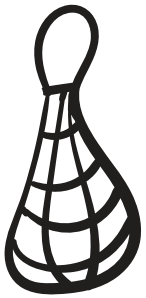

Fill in the missing numbers on the price tags.

Bonus! What four numbers would come next? _____, _____, _____, _____

© ThuVienTiengAnh.Com