Name: _____ Date: _____

Mid-Year Kindergarten Math Assessment: Measurement

Directions: Circle the object in each pair that is shorter. Color the object in each pair that is longer.

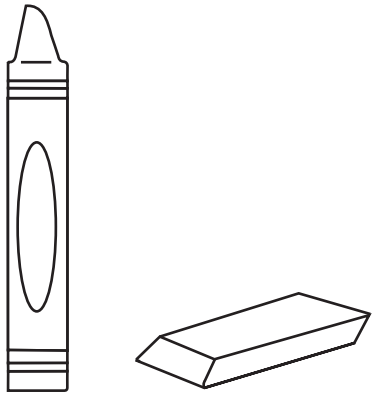

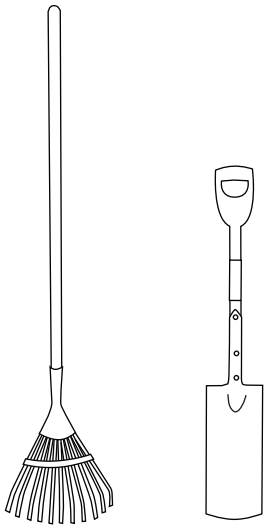

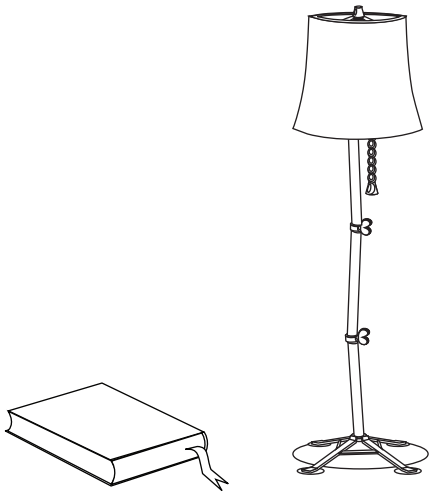

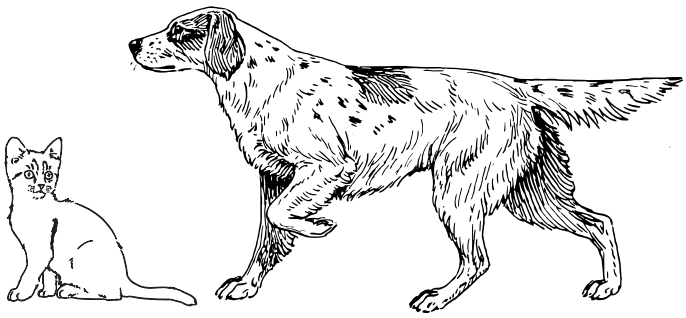

Draw something that is shorter than the pencil.

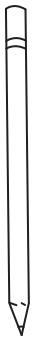

© ThuVienTiengAnh.Com