Name: _____ Date: _____

Meters Everywhere

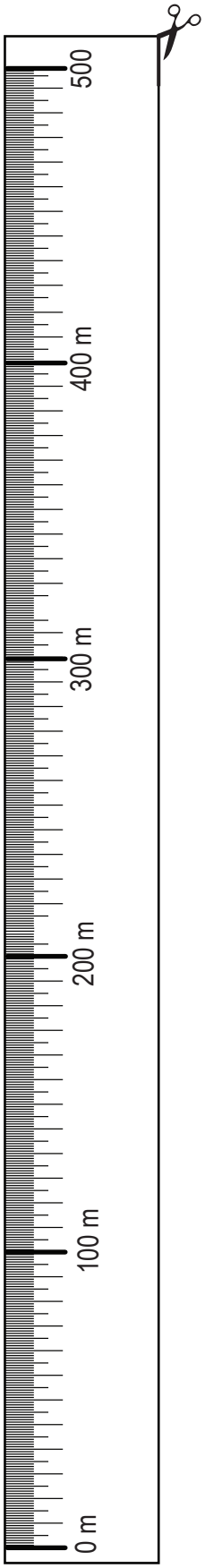

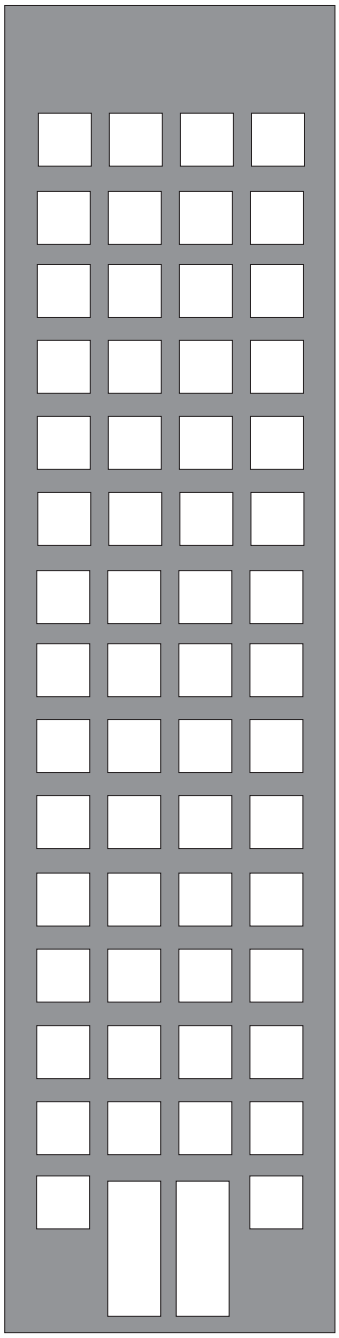

Cut out the meter stick and use it measure how long each object is.

_____ meters

_____ meters

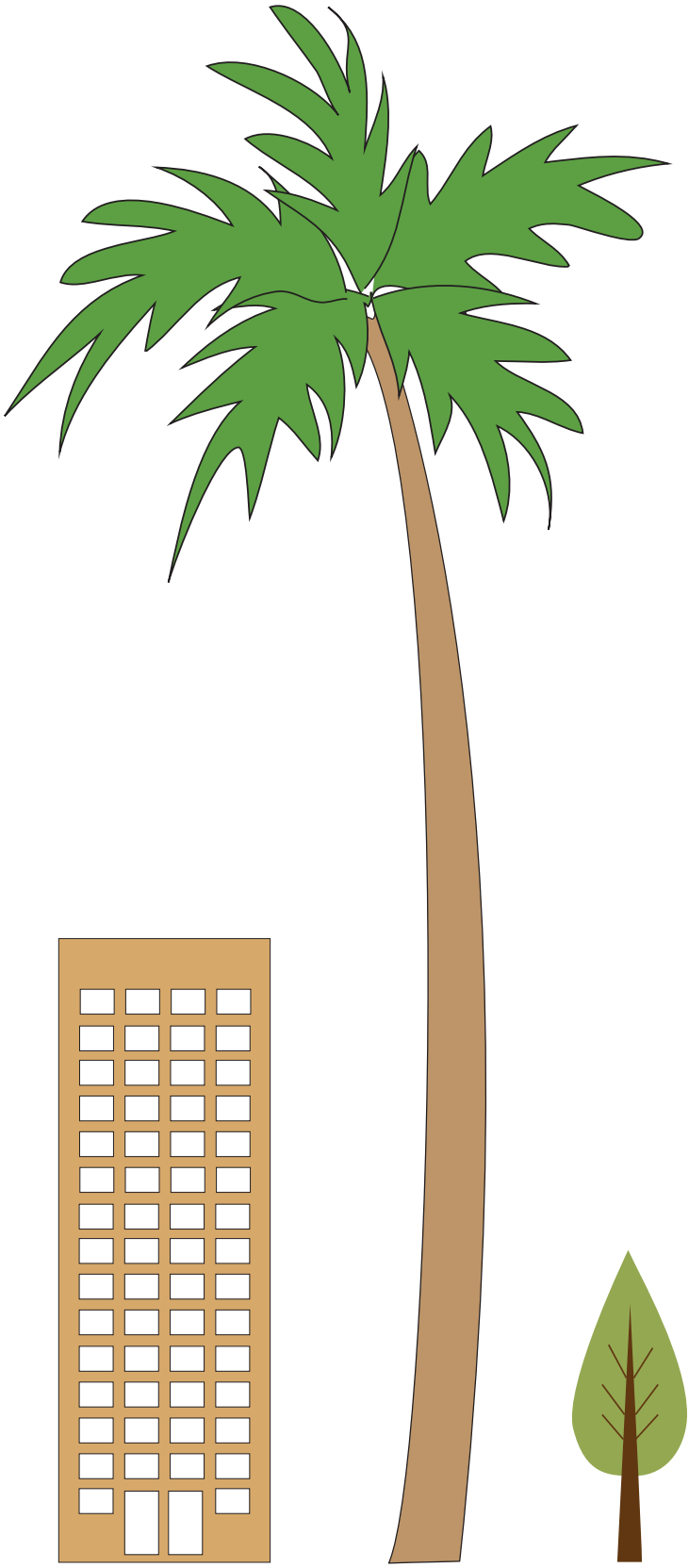

_____ meters

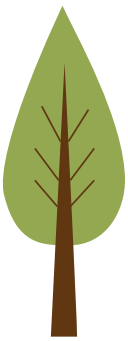

_____ meters

© ThuVienTiengAnh.Com