I'LL MEASURE THE LENGTH MYSELF

Inches are a common unit of measurement. The ruler below contains inches. Cut out the ruler. Use the ruler to measure each row. Write how many inches long each row is. *Note: The ruler is not to scale.*

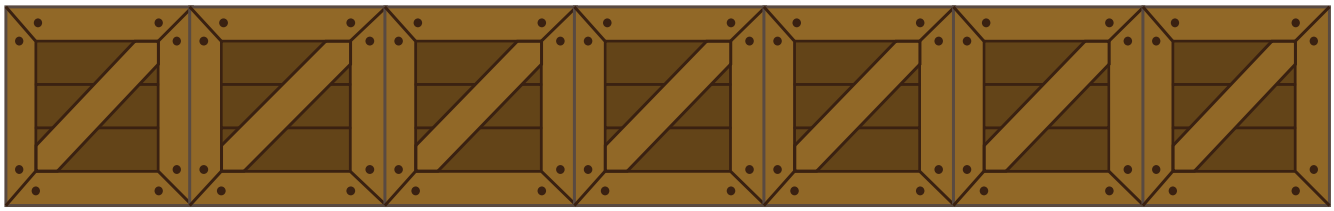

_____ inches long

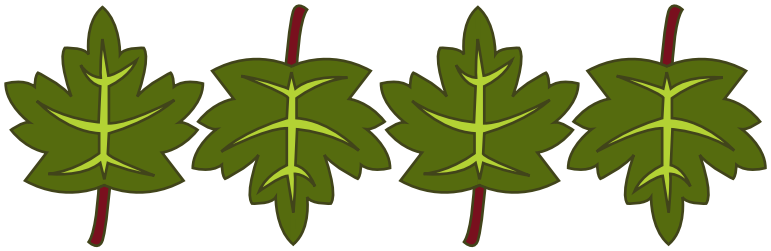

_____ inches long

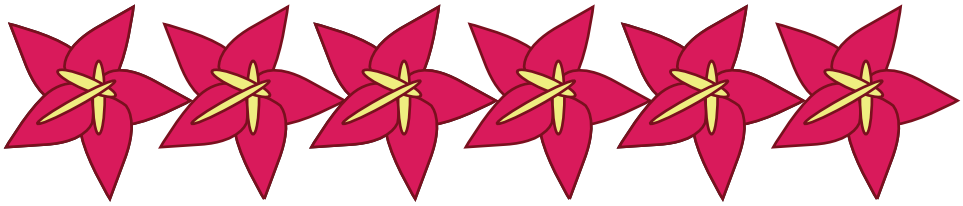

_____ inches long

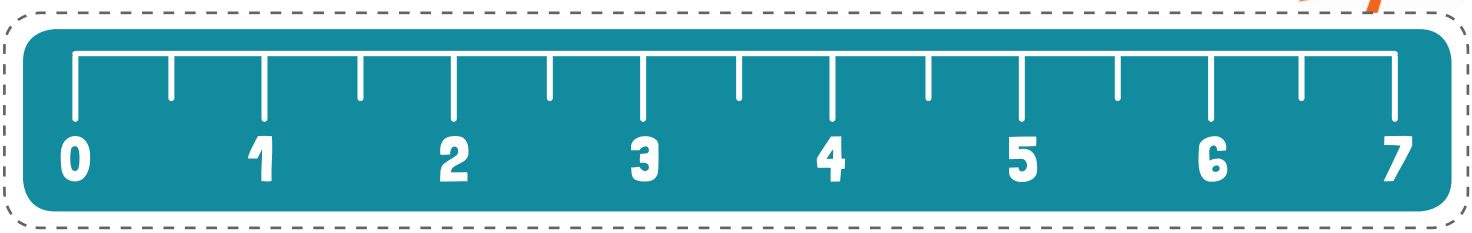

© ThuVienTiengAnh.Com