3rd Grade

Mark it!

Practice Identifying Measurement

Mark the length of the object on the ruler. See the example.

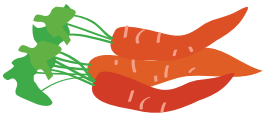

This carrot is 2.5 inches long.

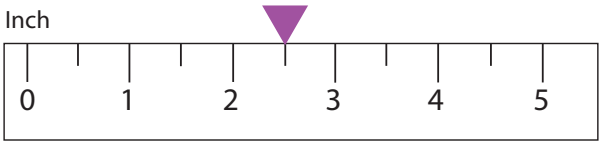

Mr. Smith's saw is 5 inches long.

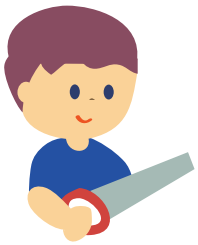

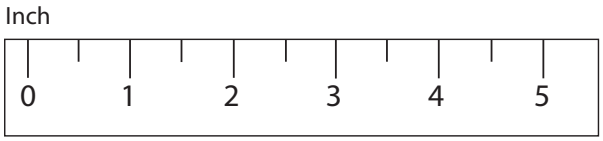

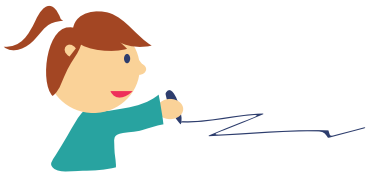

Minnie draws a line 4 feet long.

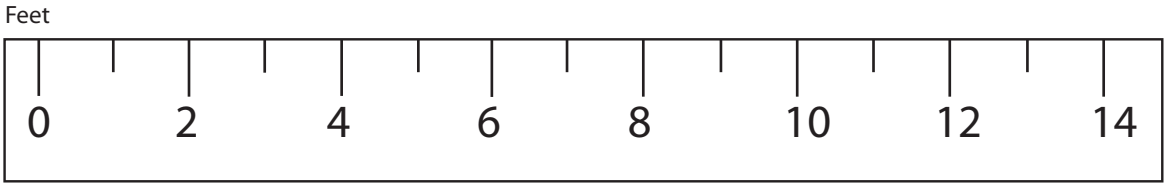

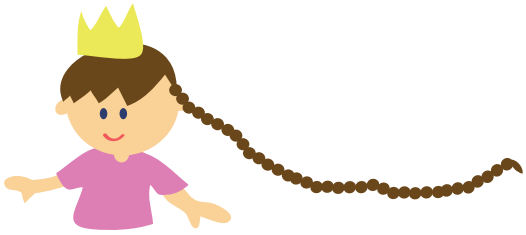

The princess' braid is 7.5 feet long.

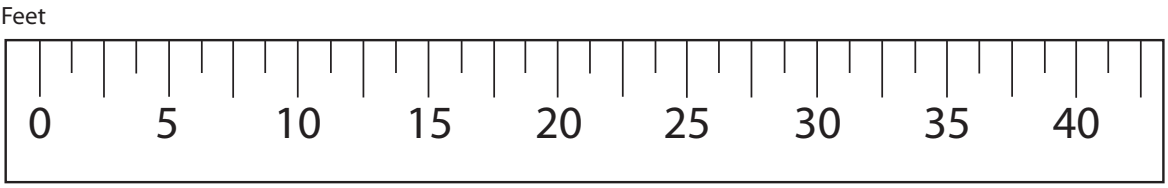

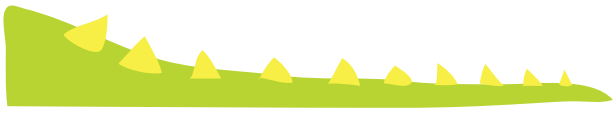

The dragon's tail is 11.5 feet long.

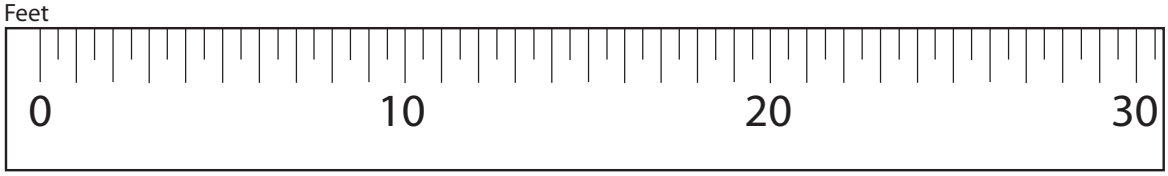

© ThuVienTiengAnh.Com