Name: _____ Date: _____

Measurement

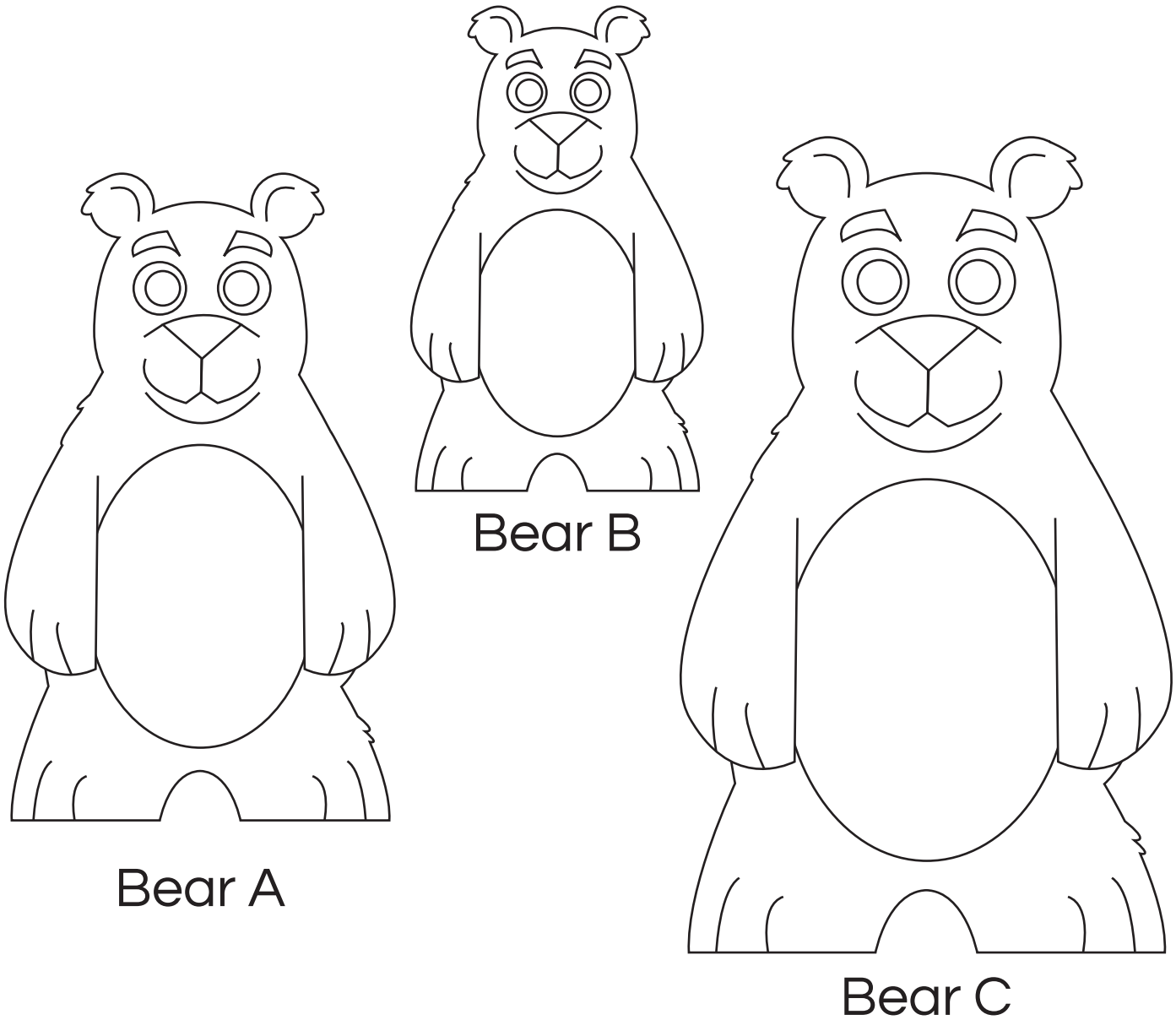

Use a ruler to measure the three bears below.

Which bear is the tallest? _____

Which bear is the shortest? _____

How tall is each bear? A _____ B _____ C _____

© ThuVienTiengAnh.Com